Naam:

JuniorEinstein.nl

# Welke klok hoort bij de digitale tijd? (hele uren)

## Oefening 1

1. Welke klok toont 1:00?

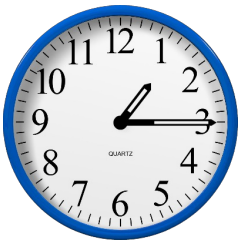
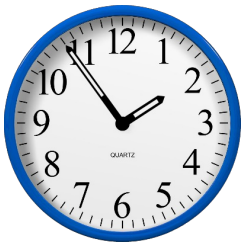
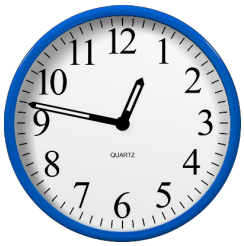
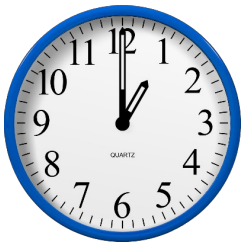

2. Welke klok toont 5:00?

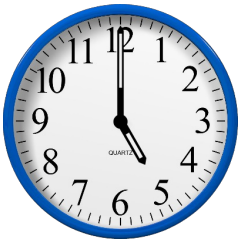
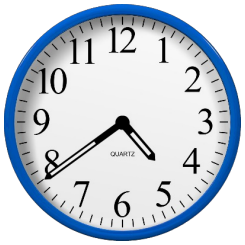
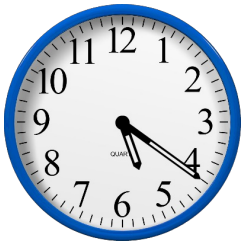
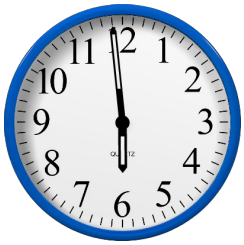

3. Welke klok toont 6:00?

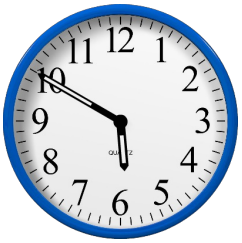
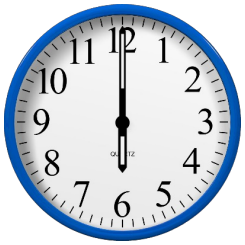
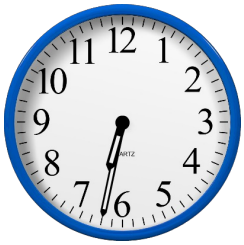
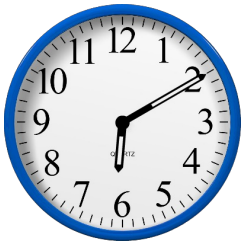

4. Welke klok toont 11:00?

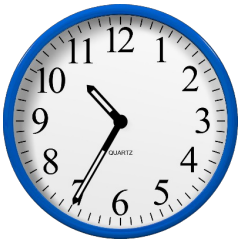
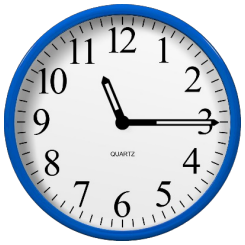
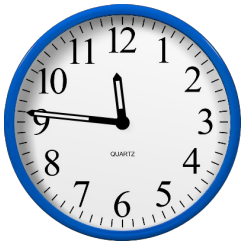
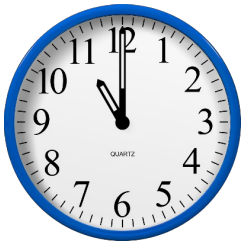

Naam:

JuniorEinstein.nl

# Welke klok hoort bij de digitale tijd? (hele uren)

## Oefening 2

1.

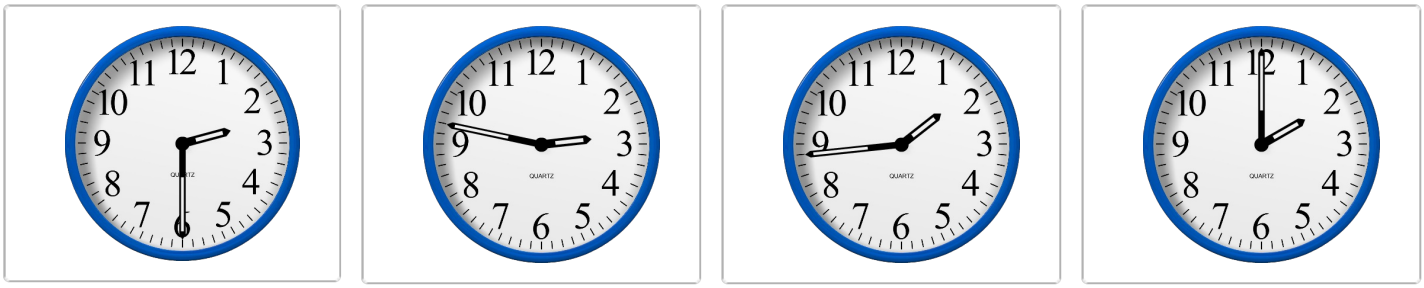

Welke klok toont 2:00?

2.

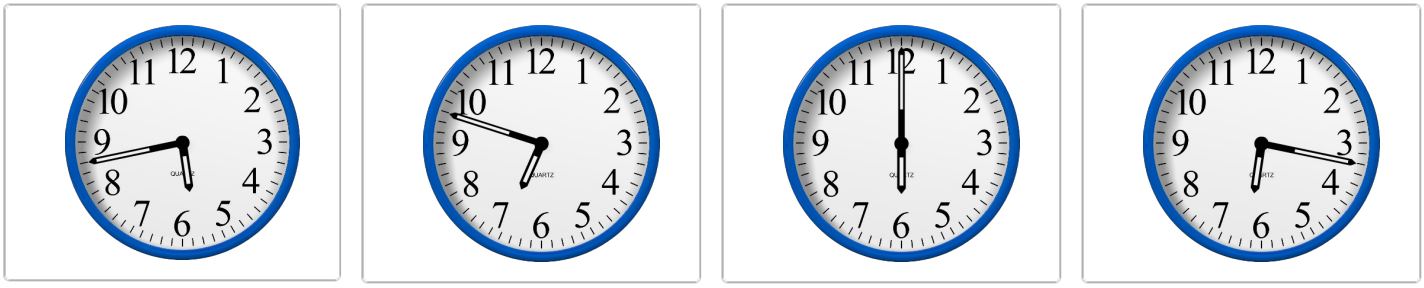

Welke klok toont 6:00?

3.

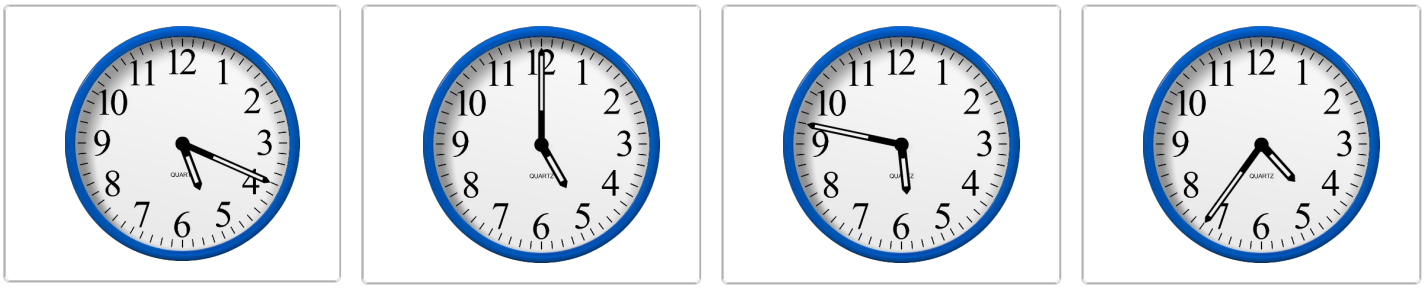

Welke klok toont 5:00?

4.

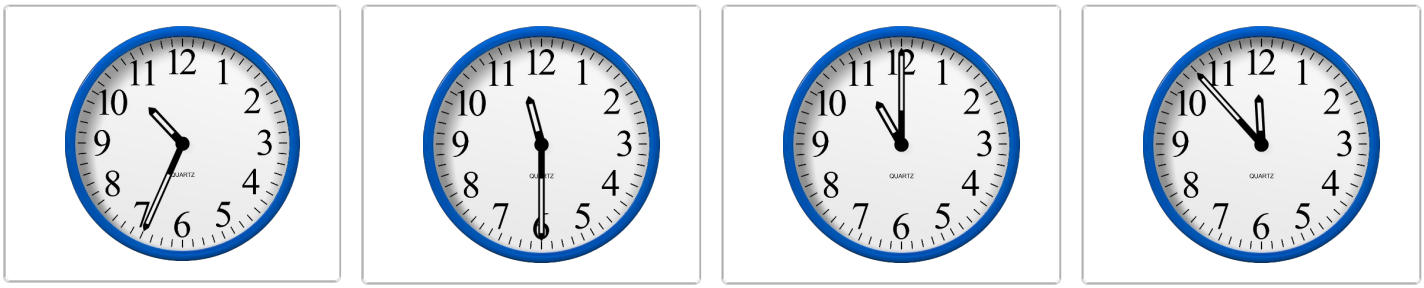

Welke klok toont 11:00?

Naam:

JuniorEinstein.nl

# Welke klok hoort bij de digitale tijd? (hele uren)

## Oefening 3

1. Welke klok toont 12:00?

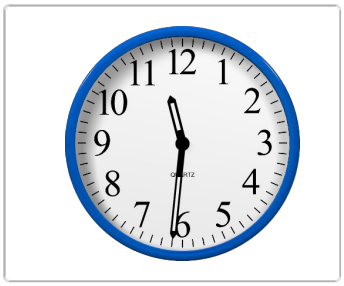
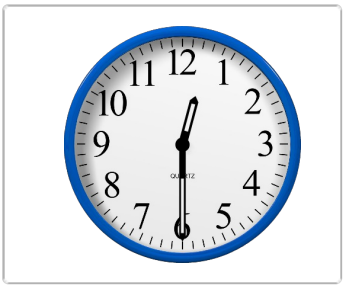
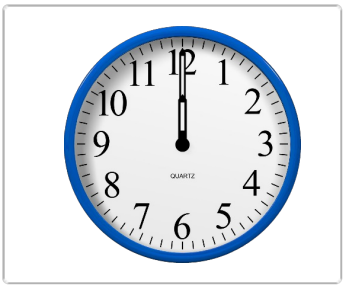
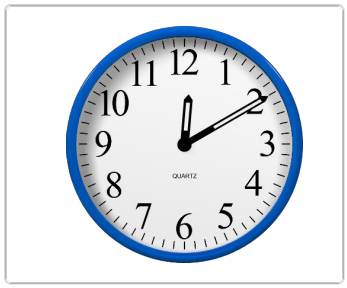

2. Welke klok toont 6:00?

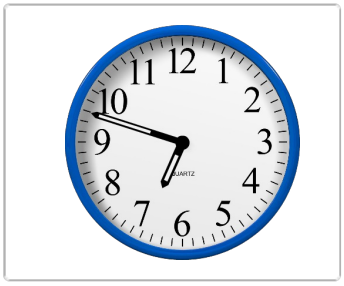
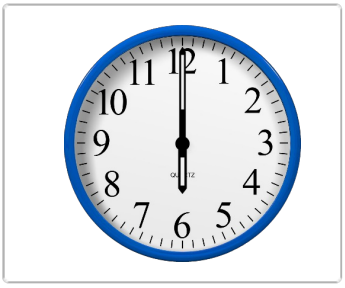
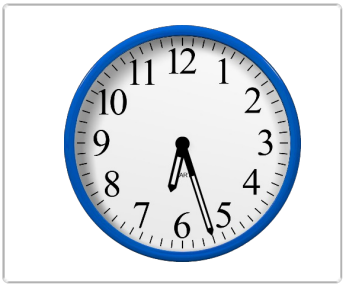
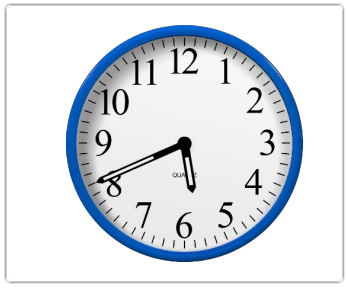

3. Welke klok toont 12:00?

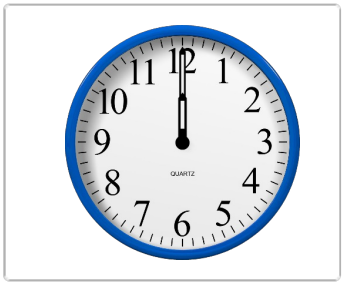
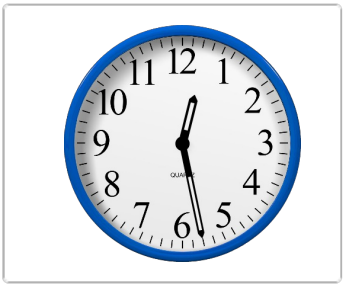
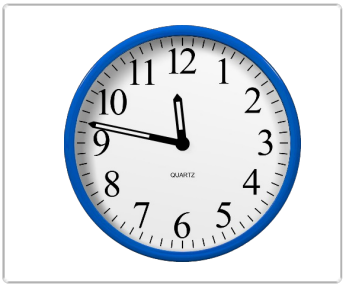
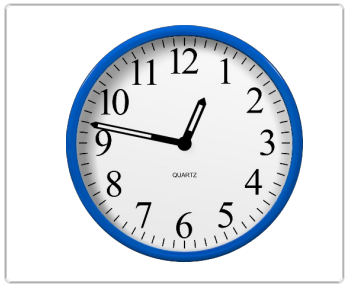

4. Welke klok toont 5:00?

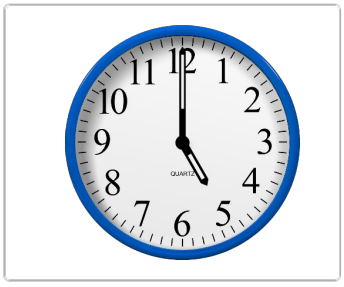
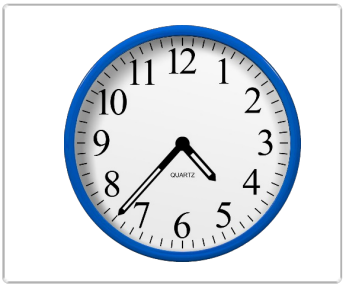
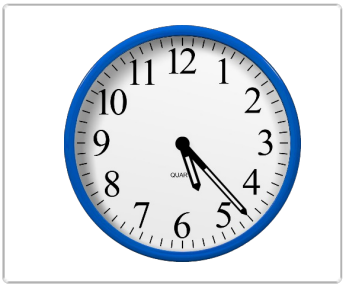
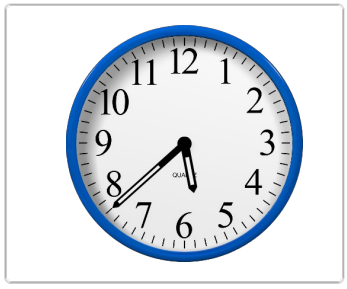

Naam:

JuniorEinstein.nl

# Welke klok hoort bij de digitale tijd? (hele uren)

## Oefening 4

1.

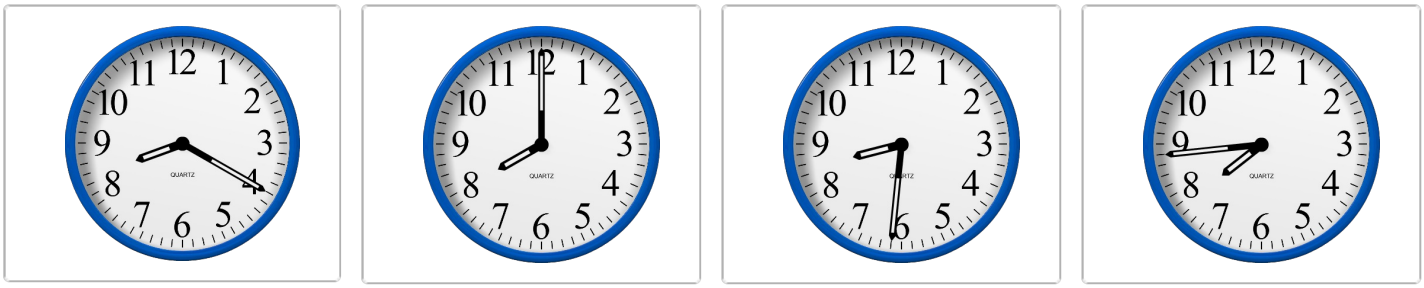

Welke klok toont 8:00?

2.

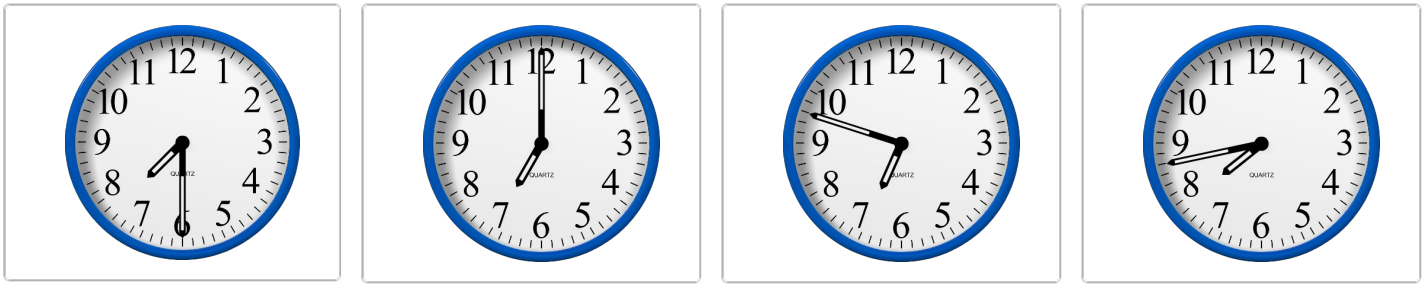

Welke klok toont 7:00?

3.

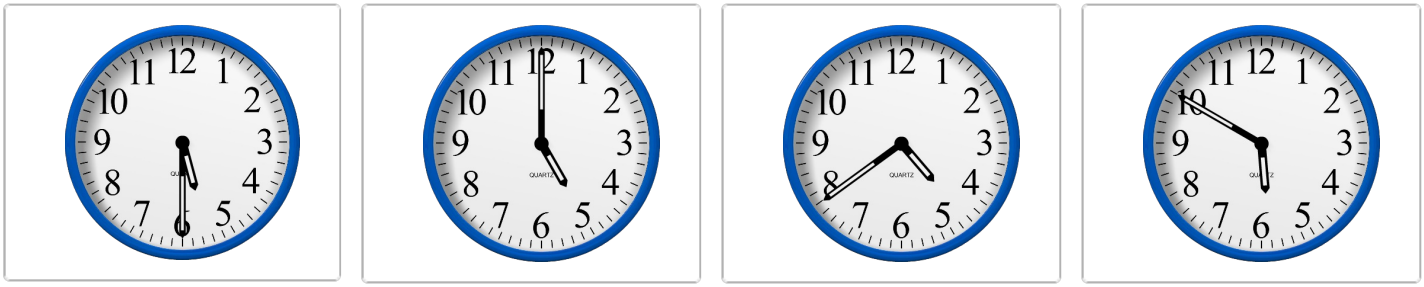

Welke klok toont 5:00?

4.

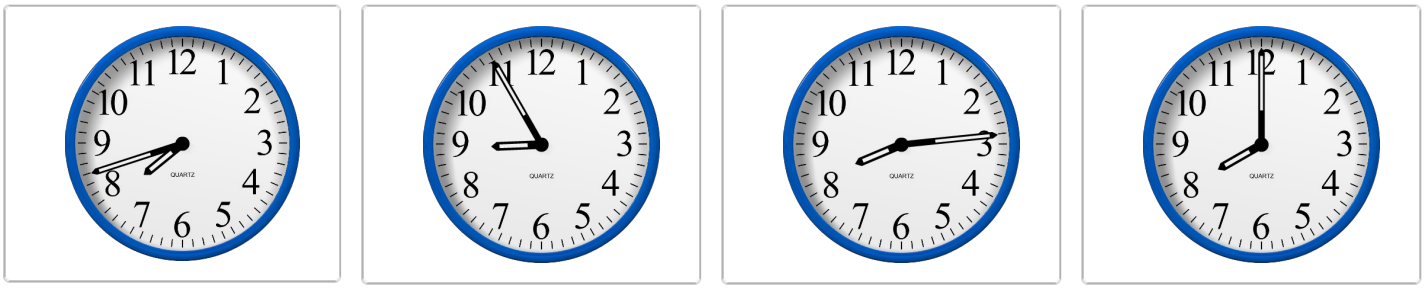

Welke klok toont 8:00?

Naam:

JuniorEinstein.nl

# Welke klok hoort bij de digitale tijd? (hele uren)

## Oefening 1

1.

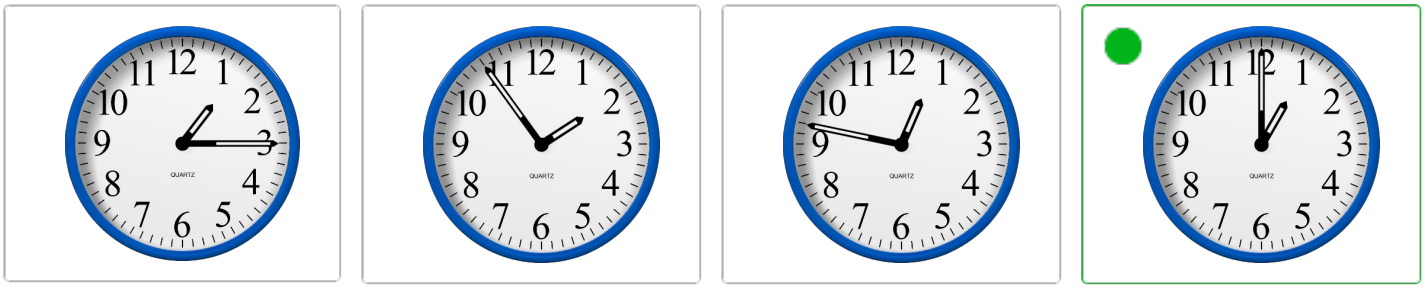

Welke klok toont 1:00?

2.

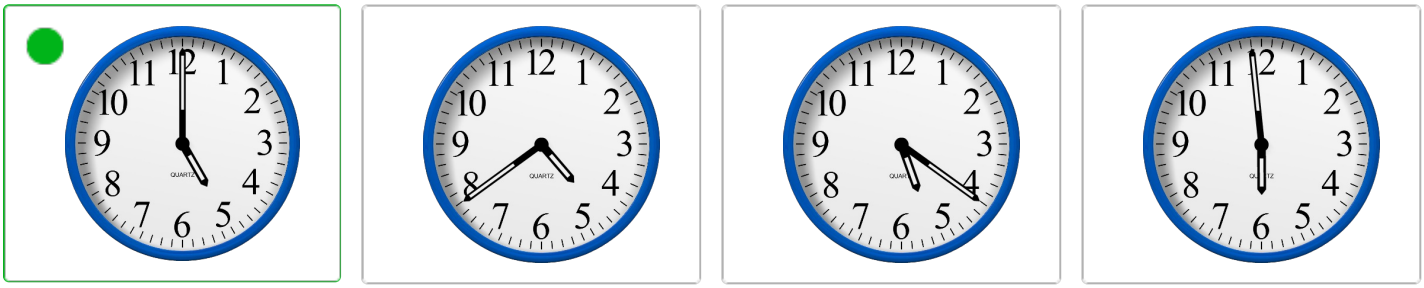

Welke klok toont 5:00?

3.

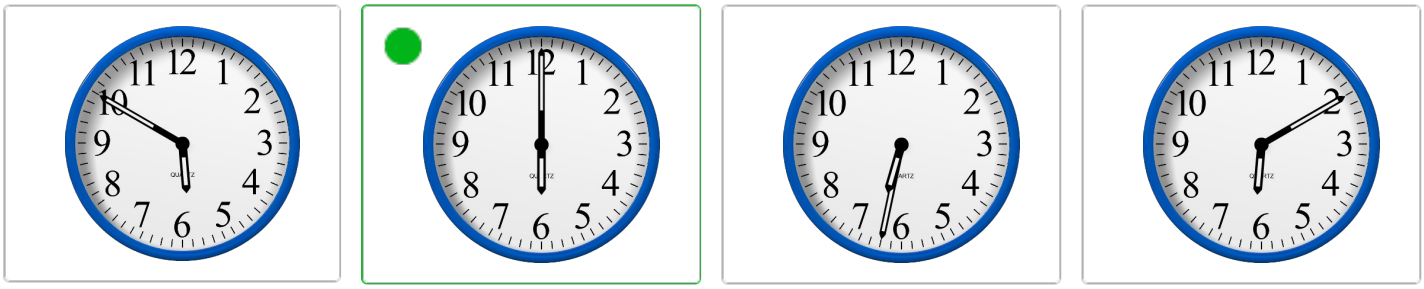

Welke klok toont 6:00?

4.

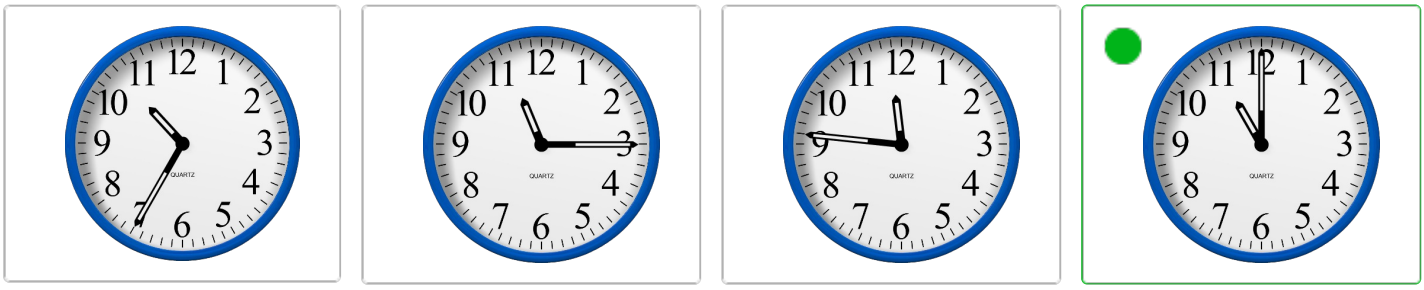

Welke klok toont 11:00?

Naam:

JuniorEinstein.nl

# Welke klok hoort bij de digitale tijd? (hele uren)

## Oefening 2

1.

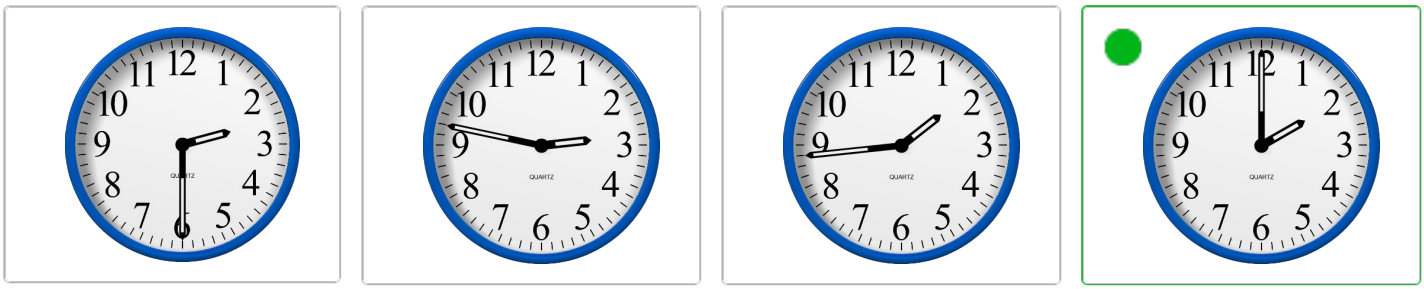

Welke klok toont 2:00?

2.

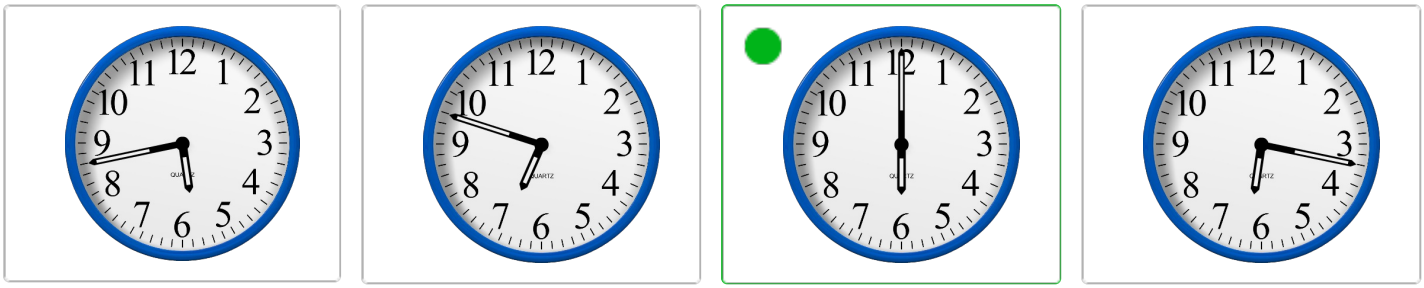

Welke klok toont 6:00?

3.

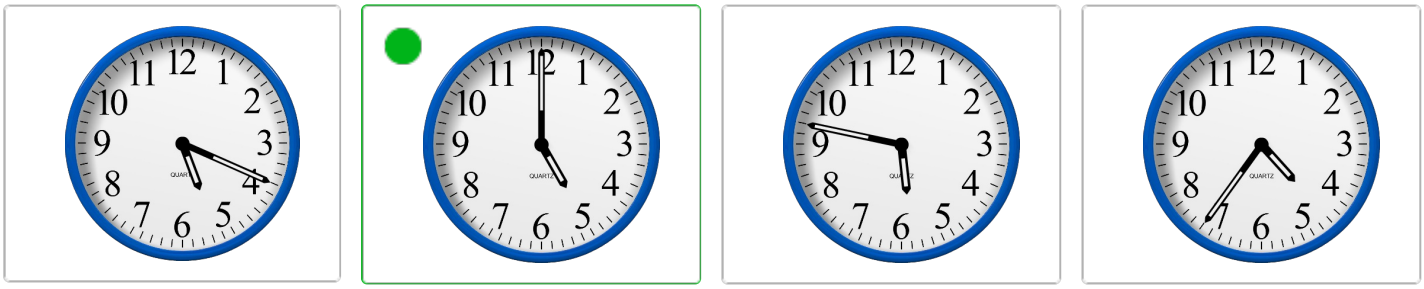

Welke klok toont 5:00?

4.

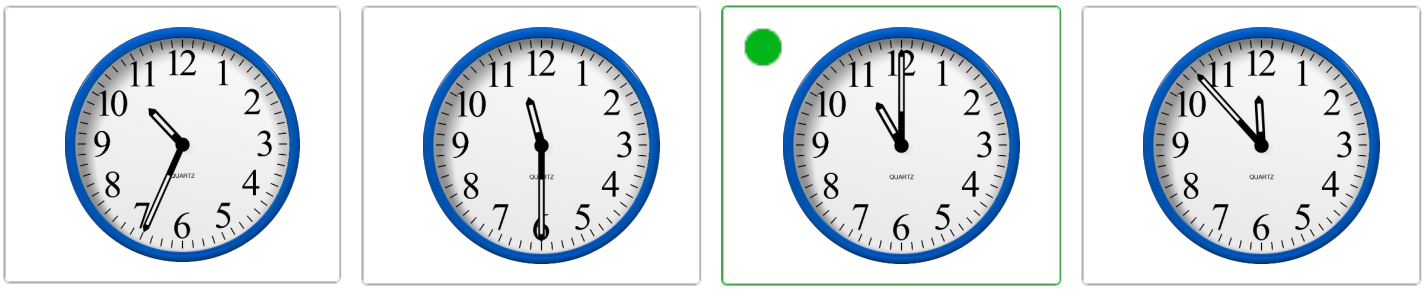

Welke klok toont 11:00?

Naam:

JuniorEinstein.nl

# Welke klok hoort bij de digitale tijd? (hele uren)

## Oefening 3

1.

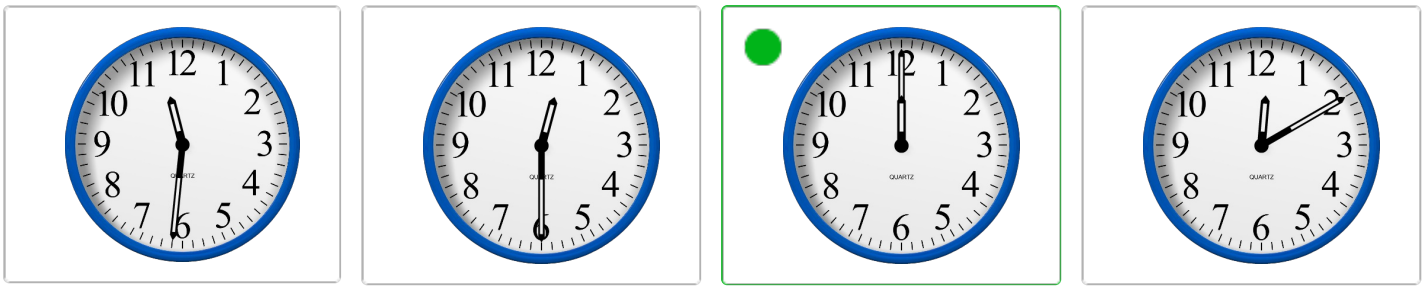

Welke klok toont 12:00?

2.

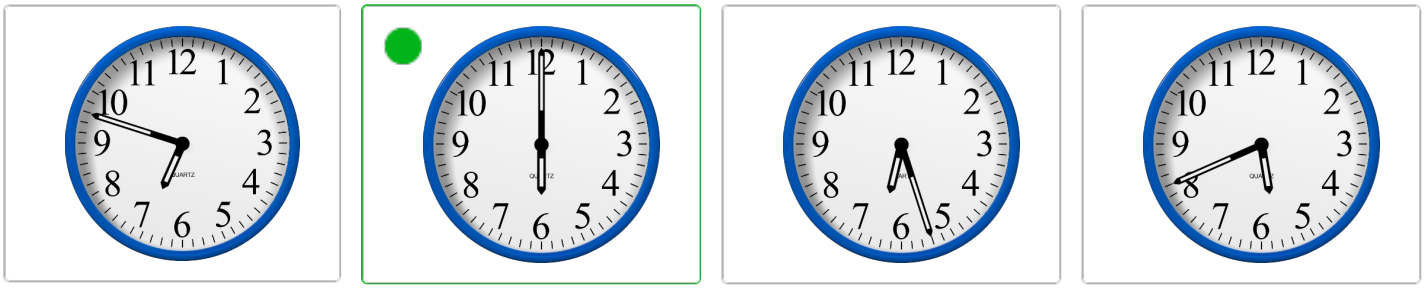

Welke klok toont 6:00?

3.

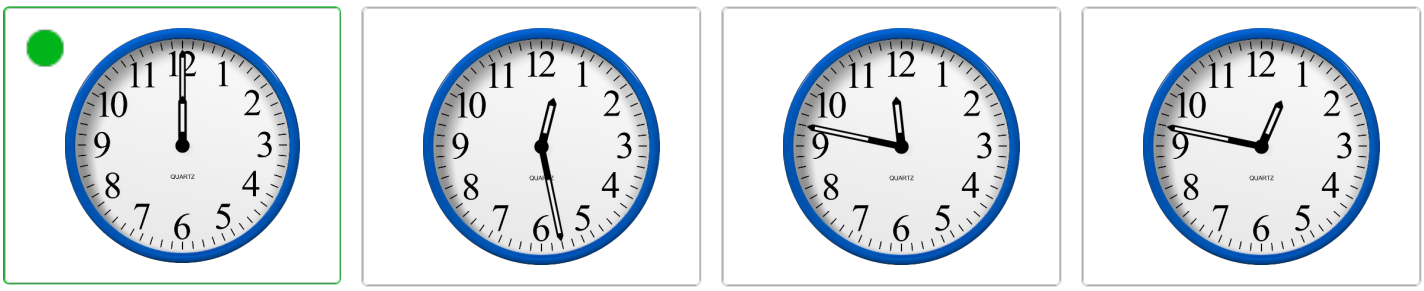

Welke klok toont 12:00?

4.

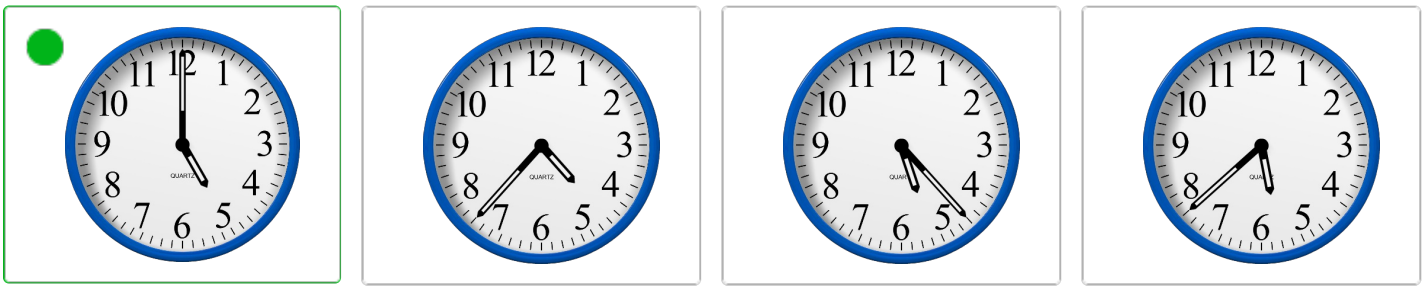

Welke klok toont 5:00?

Naam:

JuniorEinstein.nl

# Welke klok hoort bij de digitale tijd? (hele uren)

## Oefening 4

1.

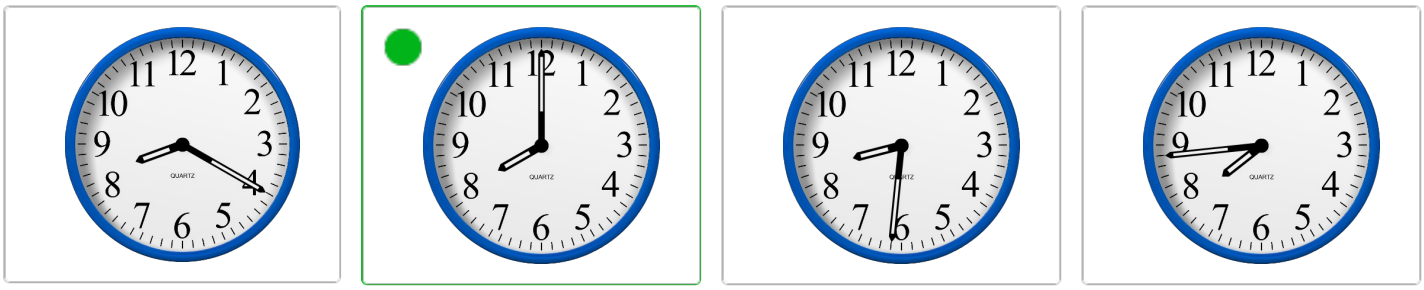

Welke klok toont 8:00?

2.

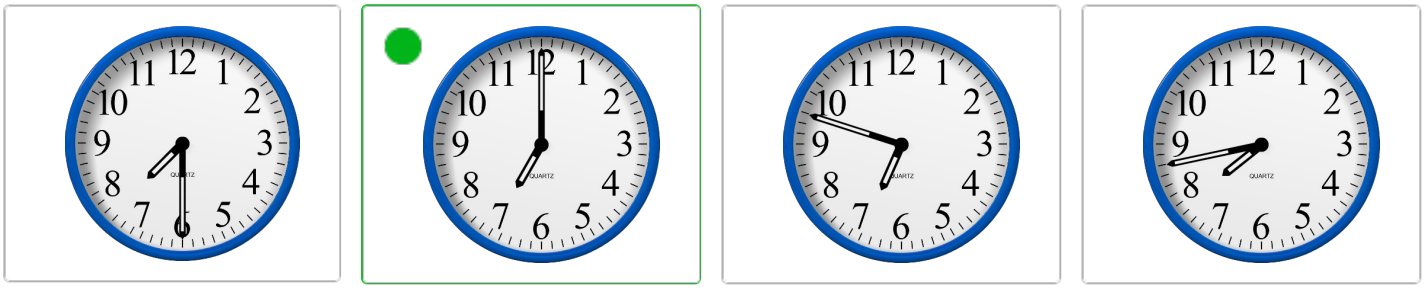

Welke klok toont 7:00?

3.

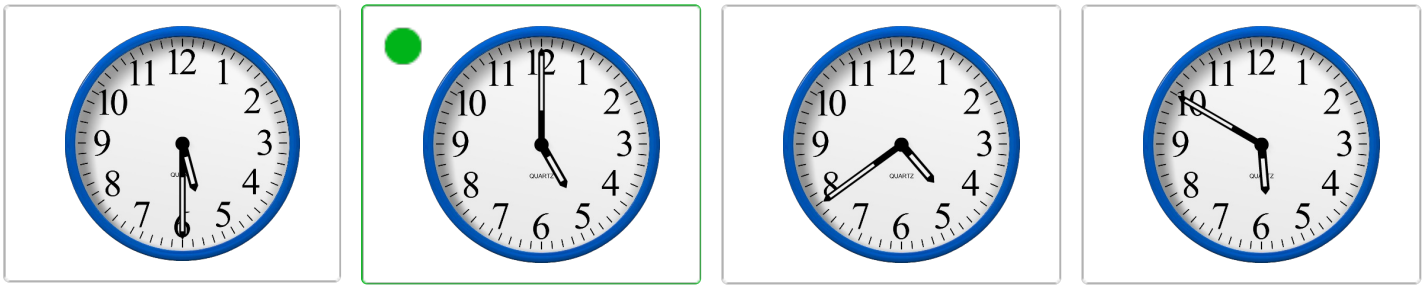

Welke klok toont 5:00?

4.

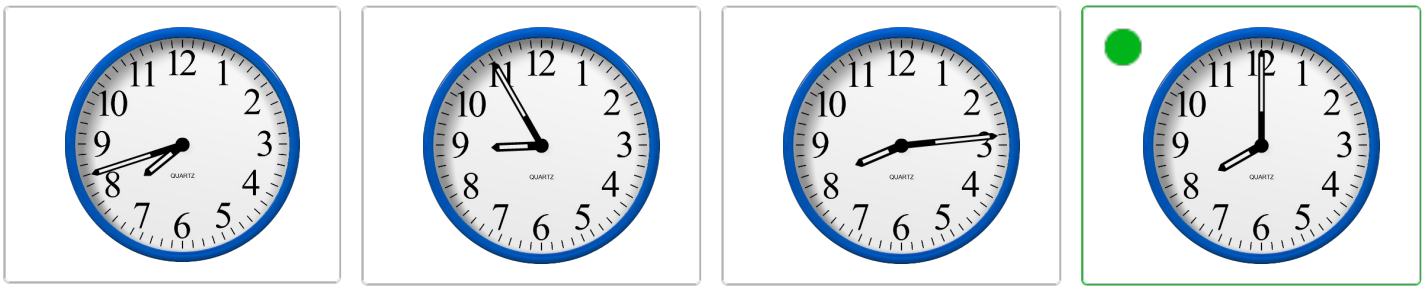

Welke klok toont 8:00?