Naam:

JuniorEinstein.nl

Welke klok hoort bij de digitale tijd? (hele, halve uren en kwartieren)

Oefening 1

1. Welke klok toont 7:30?

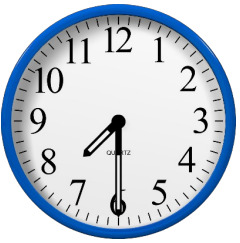
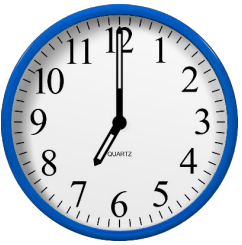
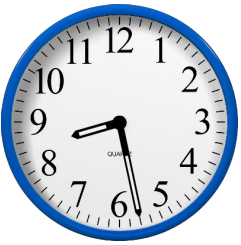
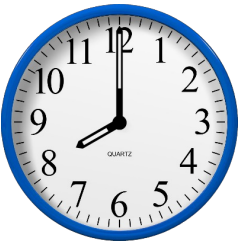

2. Welke klok toont 8:15?

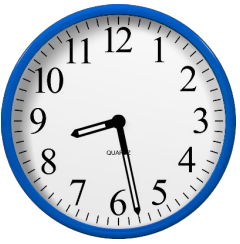
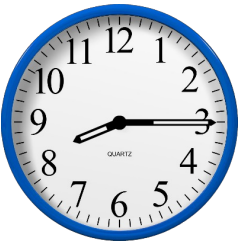
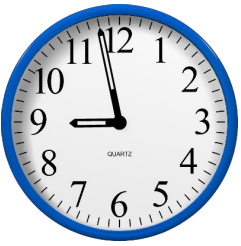
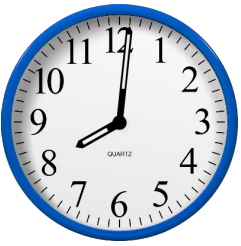

3. Welke klok toont 3:15?

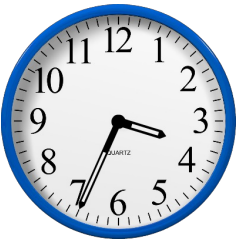
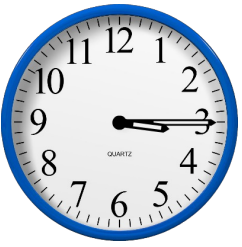
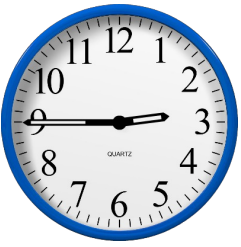
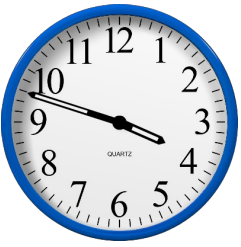

4. Welke klok toont 10:15?

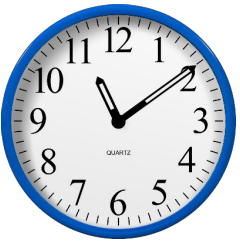
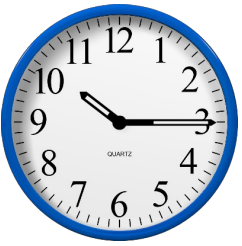
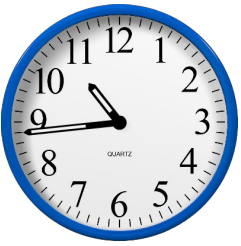
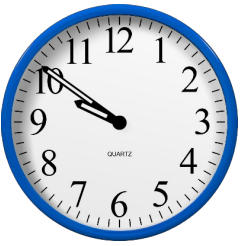

Naam:

JuniorEinstein.nl

Welke klok hoort bij de digitale tijd? (hele, halve uren en kwartieren)

Oefening 2

1. Welke klok toont 9:45?

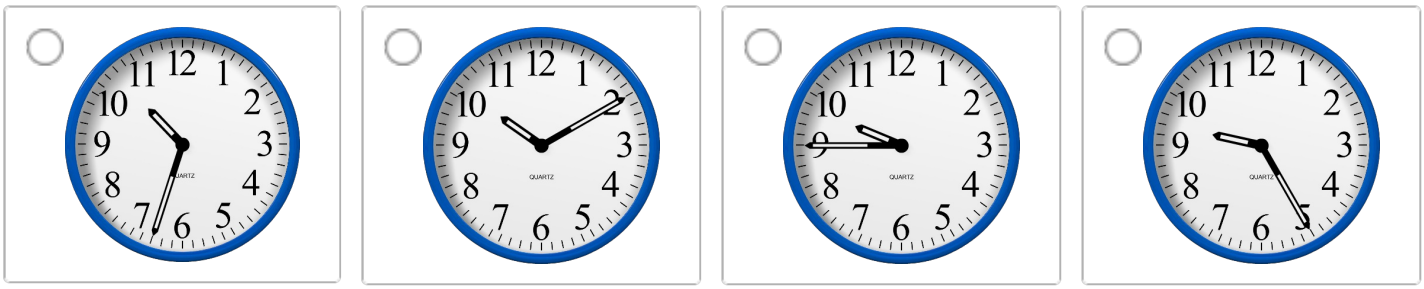

2. Welke klok toont 10:45?

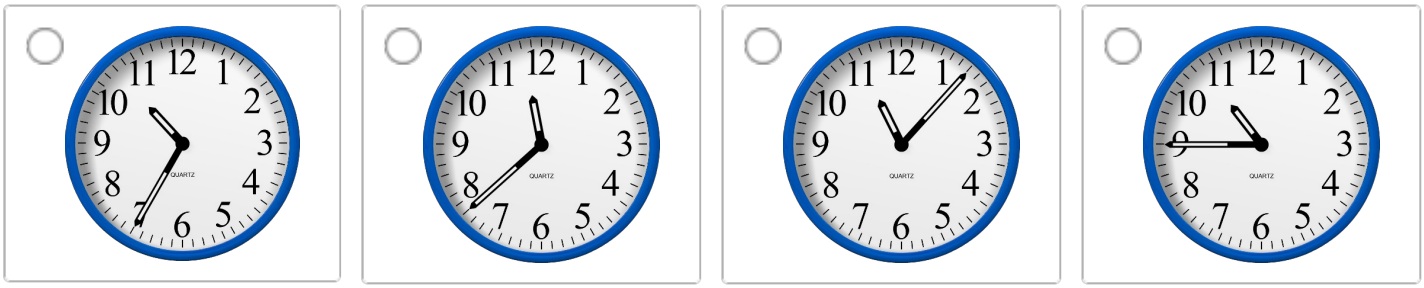

3. Welke klok toont 1:15?

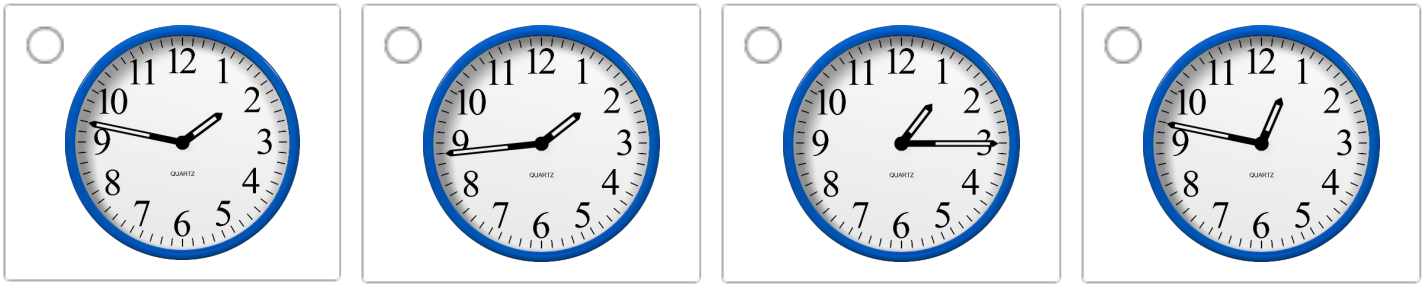

4. Welke klok toont 10:30?

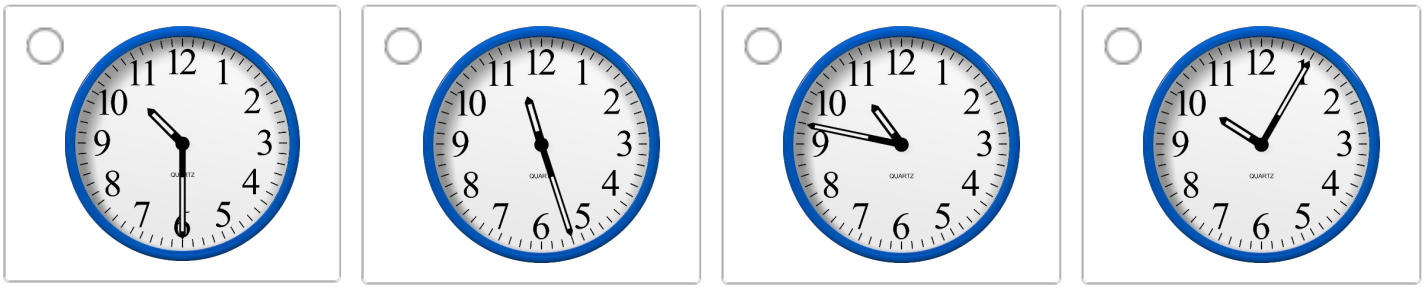

Naam:

JuniorEinstein.nl

Welke klok hoort bij de digitale tijd? (hele, halve uren en kwartieren)

Oefening 3

1.

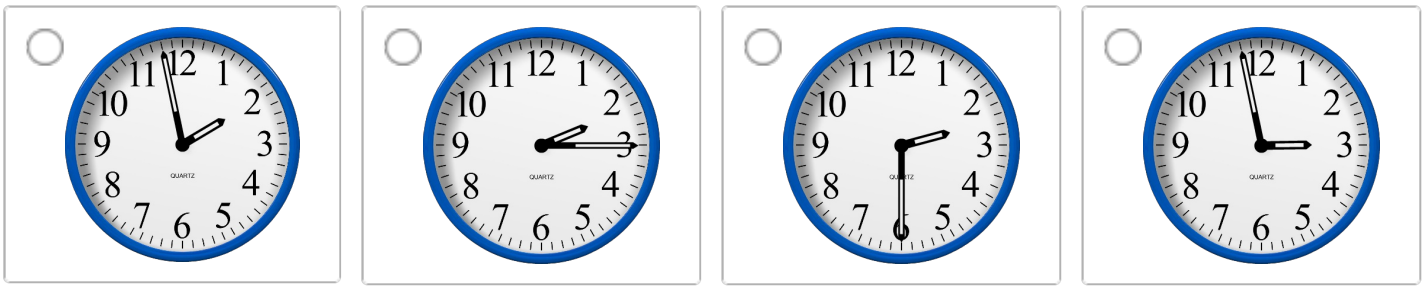

Welke klok toont 2:15?

2.

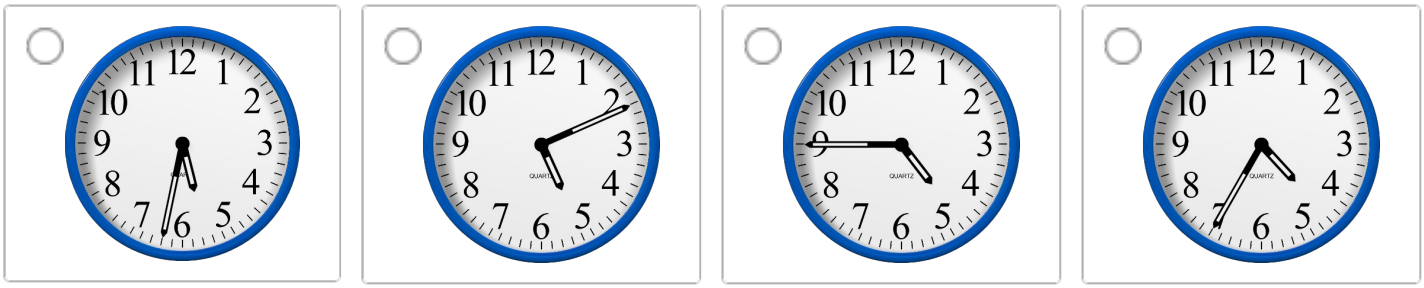

Welke klok toont 4:45?

3.

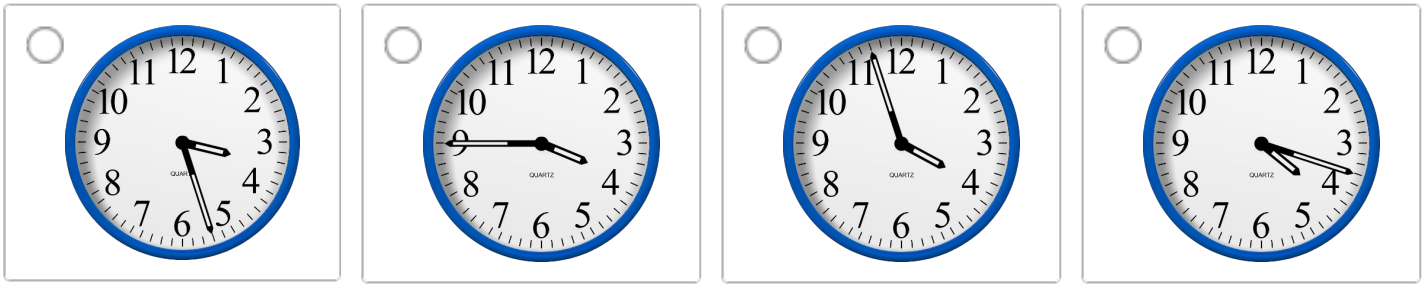

Welke klok toont 3:45?

4.

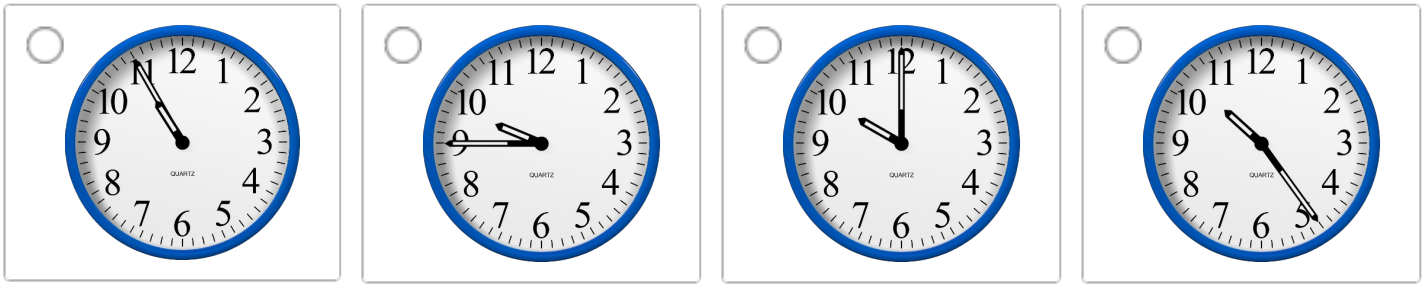

Welke klok toont 10:00?

Naam:

JuniorEinstein.nl

Welke klok hoort bij de digitale tijd? (hele, halve uren en kwartieren)

Oefening 4

1.

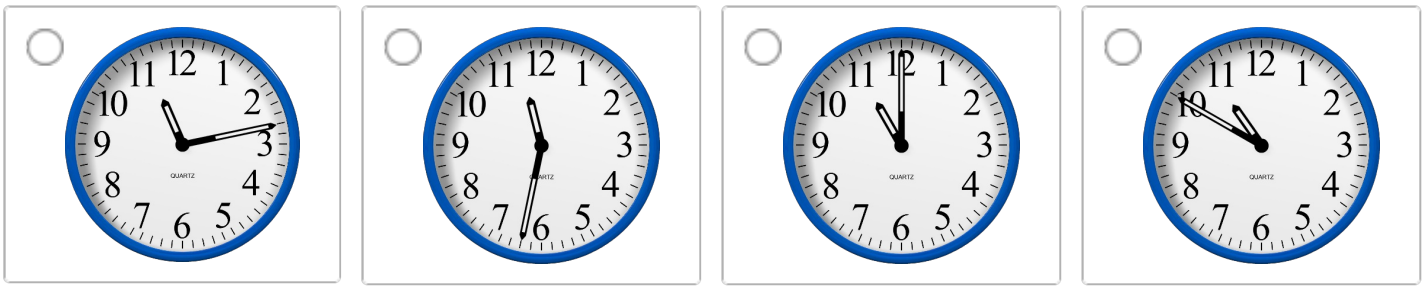

Welke klok toont 11:00?

2.

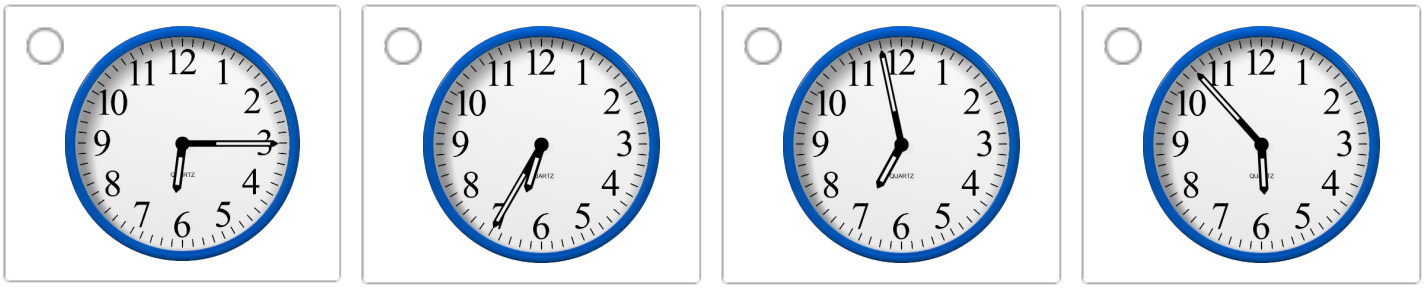

Welke klok toont 6:15?

3.

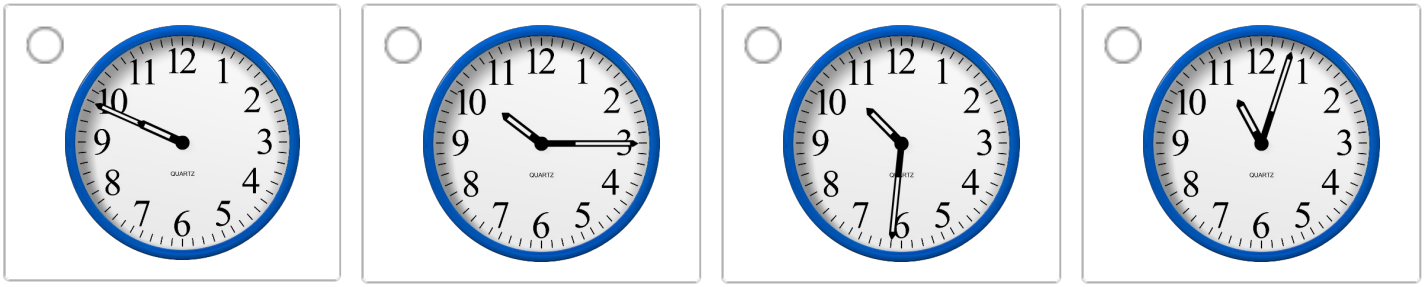

Welke klok toont 10:15?

4.

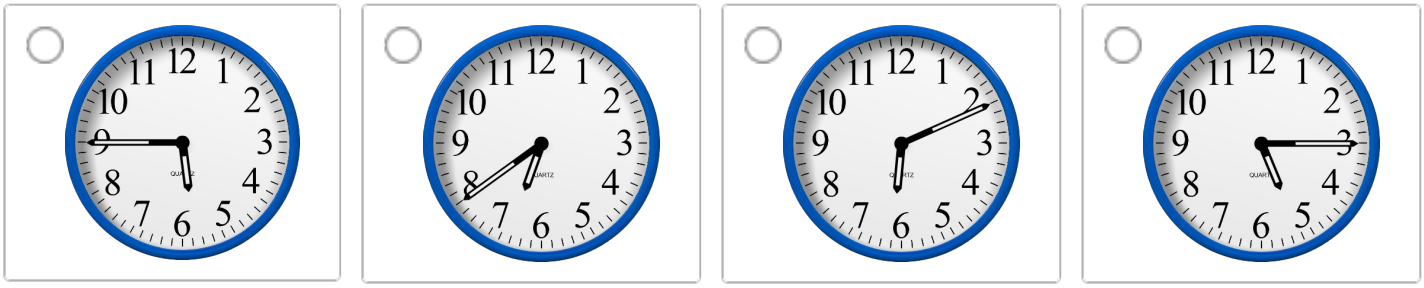

Welke klok toont 5:45?

Naam:

JuniorEinstein.nl

Welke klok hoort bij de digitale tijd? (hele, halve uren en kwartieren)

Oefening 1

1. Welke klok toont 7:30?

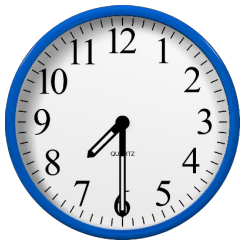
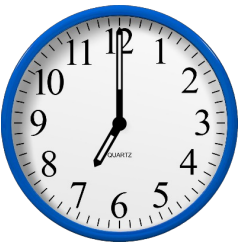
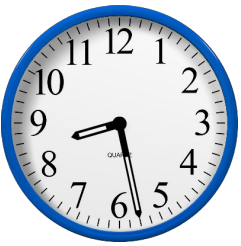
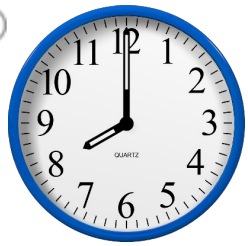

2. Welke klok toont 8:15?

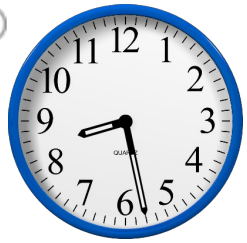
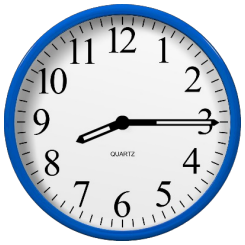
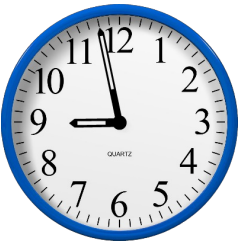
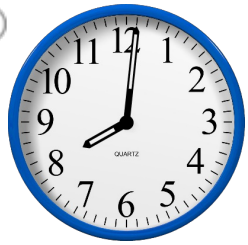

3. Welke klok toont 3:15?

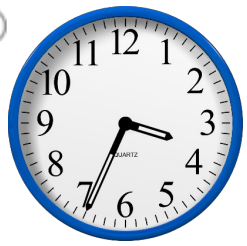
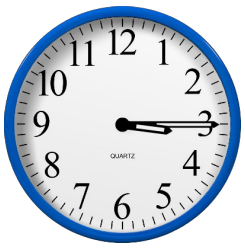
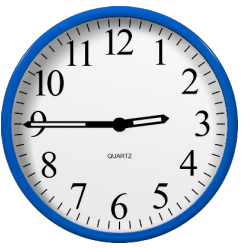
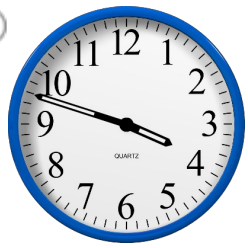

4. Welke klok toont 10:15?

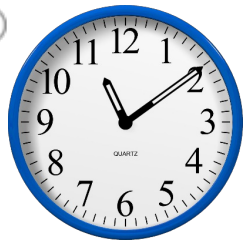
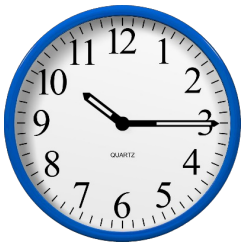
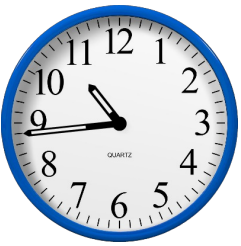
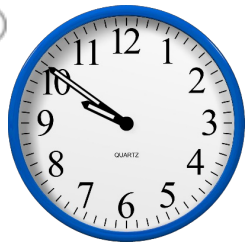

Naam:

JuniorEinstein.nl

Welke klok hoort bij de digitale tijd? (hele, halve uren en kwartieren)

Oefening 2

1. Welke klok toont 9:45?

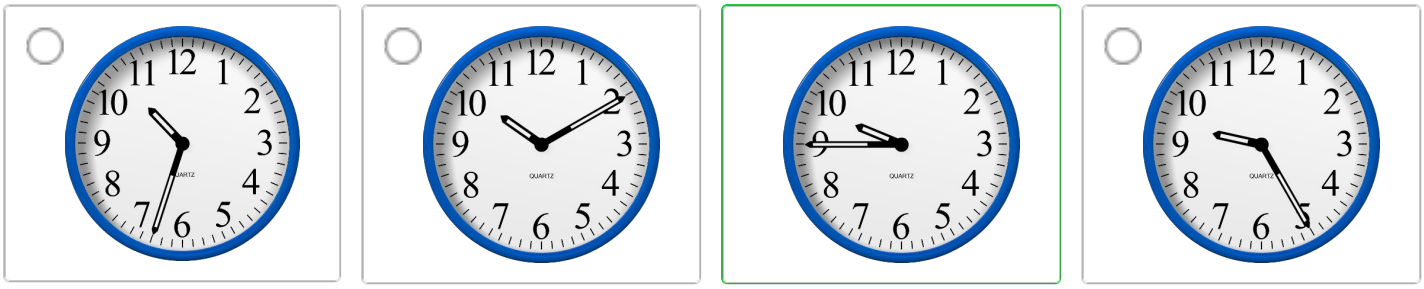

2. Welke klok toont 10:45?

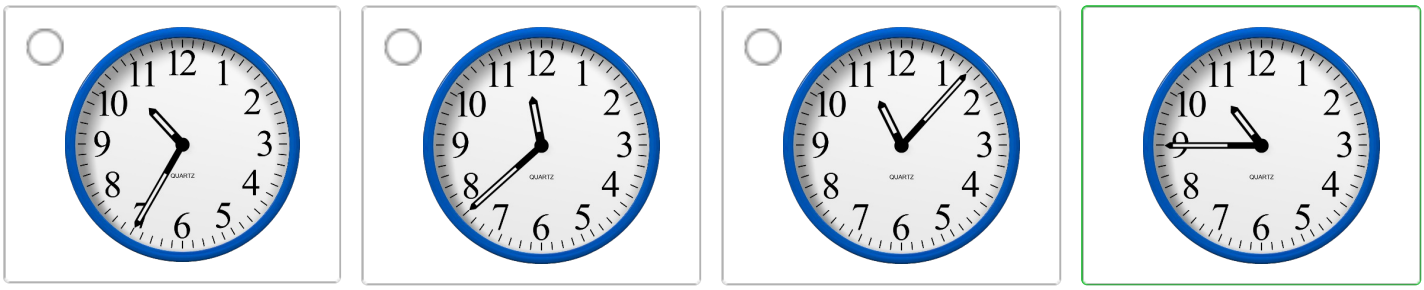

3. Welke klok toont 1:15?

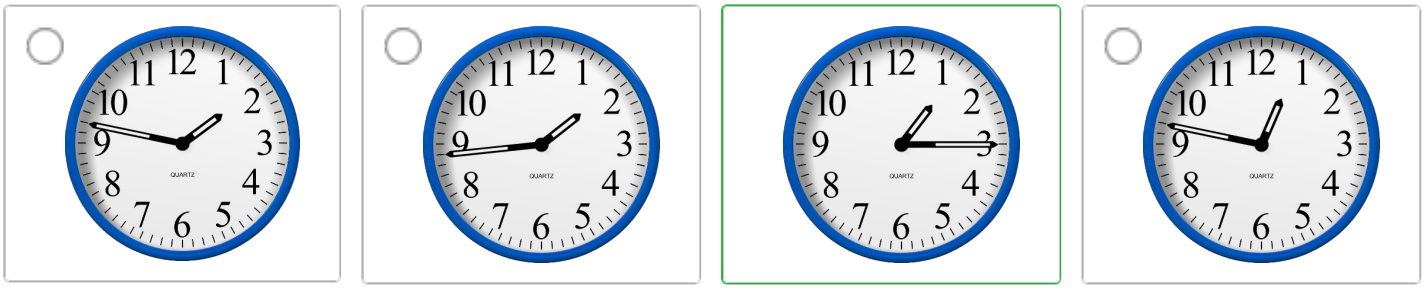

4. Welke klok toont 10:30?

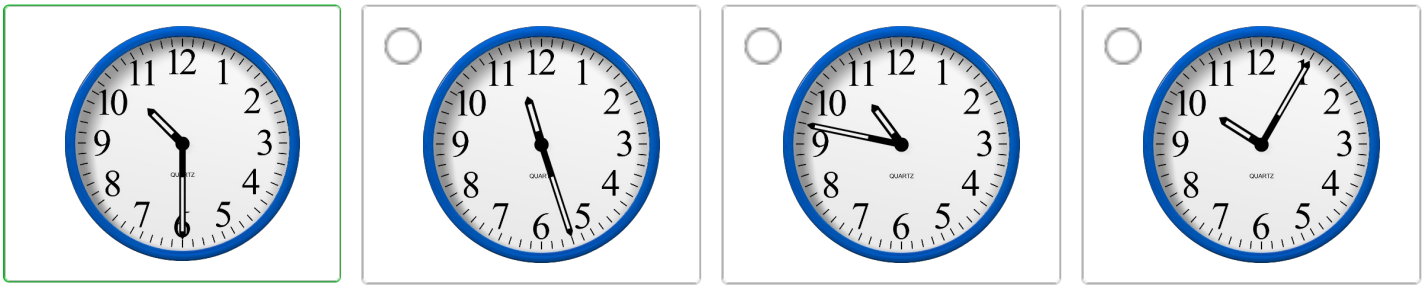

Naam:

JuniorEinstein.nl

Welke klok hoort bij de digitale tijd? (hele, halve uren en kwartieren)

Oefening 3

1.

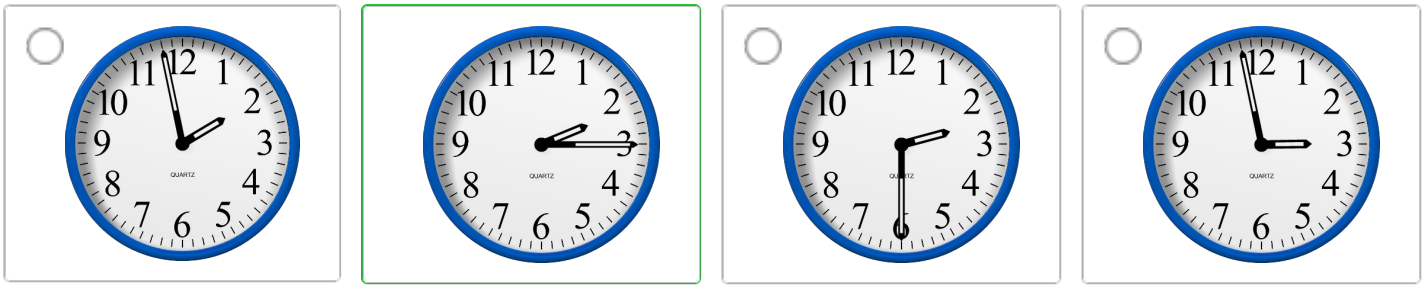

Welke klok toont 2:15?

2.

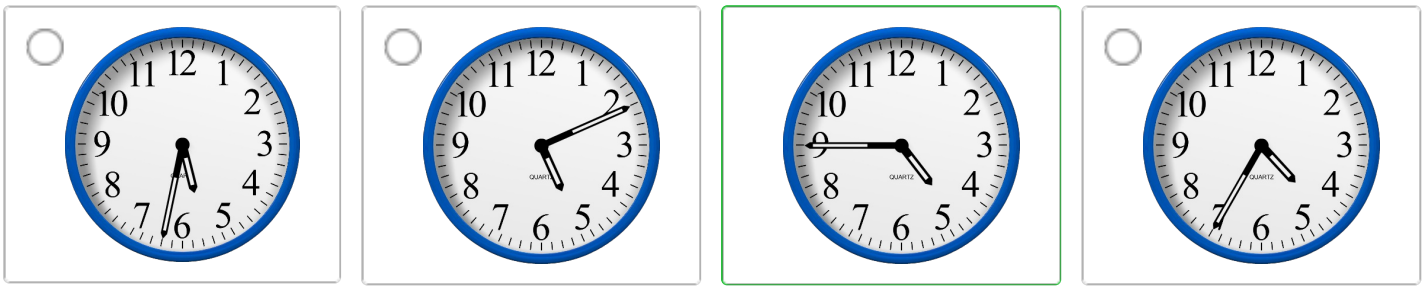

Welke klok toont 4:45?

3.

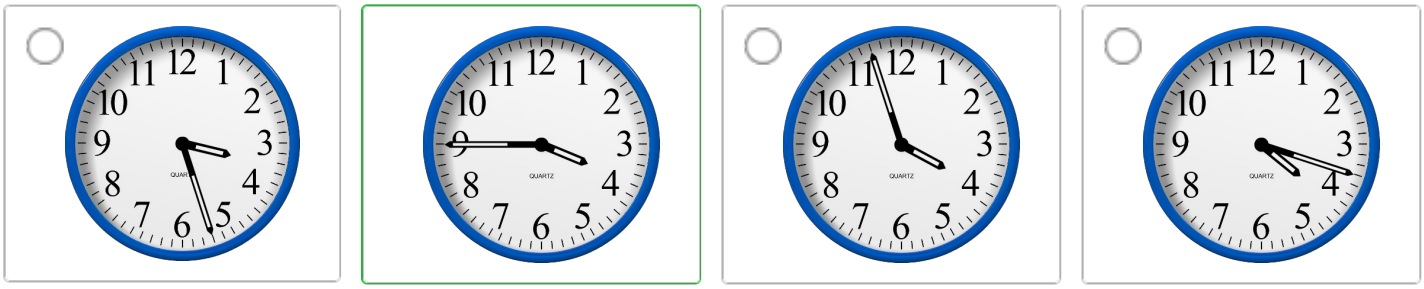

Welke klok toont 3:45?

4.

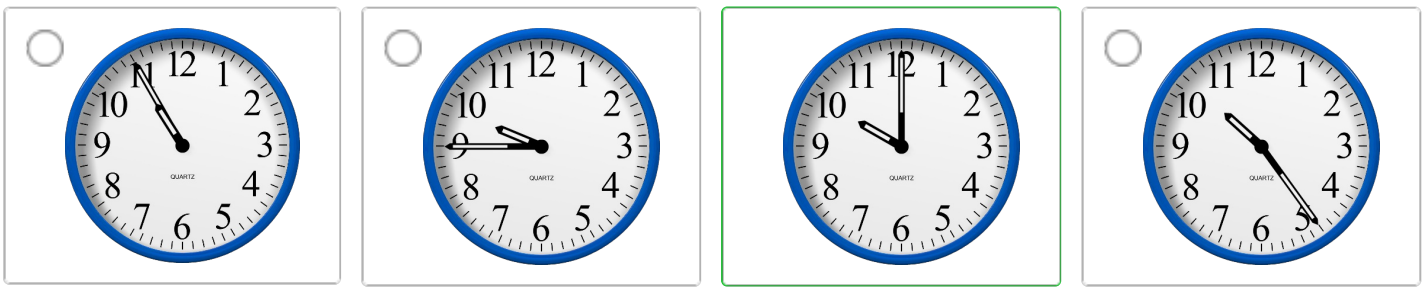

Welke klok toont 10:00?

Naam:

JuniorEinstein.nl

Welke klok hoort bij de digitale tijd? (hele, halve uren en kwartieren)

Oefening 4

1. Welke klok toont 11:00?

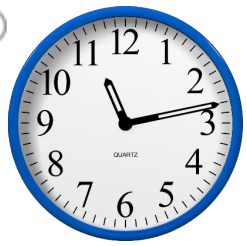
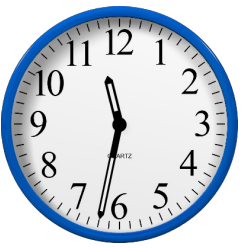
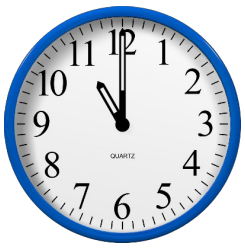
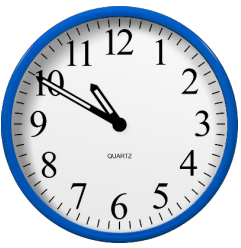

2. Welke klok toont 6:15?

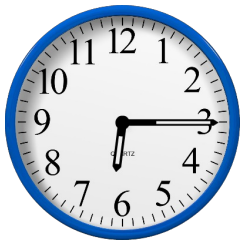
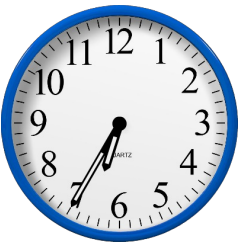
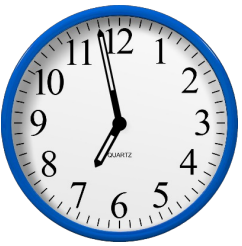
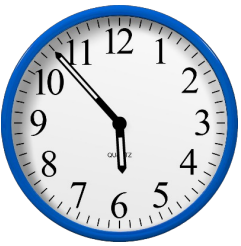

3. Welke klok toont 10:15?

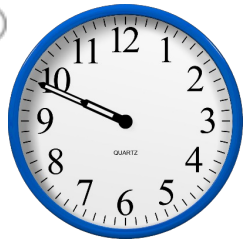
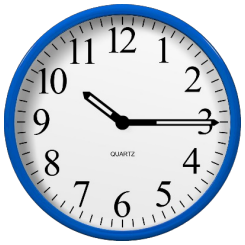
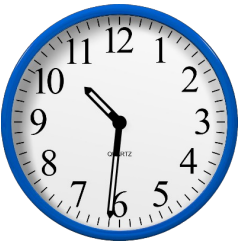
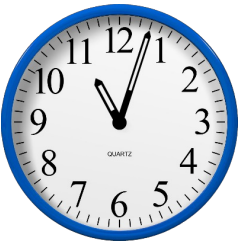

4. Welke klok toont 5:45?

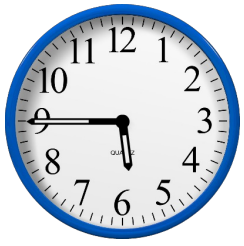
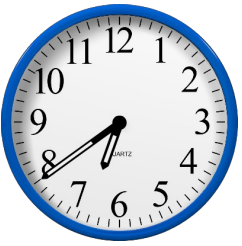
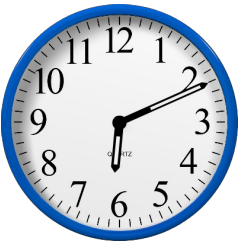
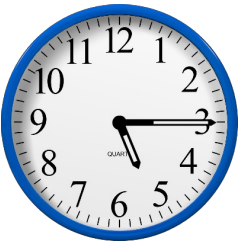