Naam:

JuniorEinstein.nl

Welke klok hoort bij de digitale tijd? (hele en halve uren)

Oefening 1

1. Welke klok toont 4:30?

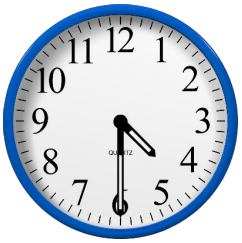
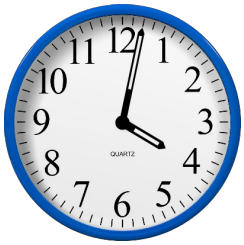
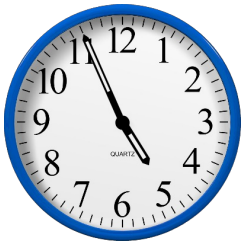
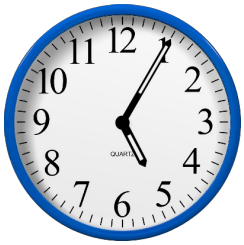

2. Welke klok toont 2:30?

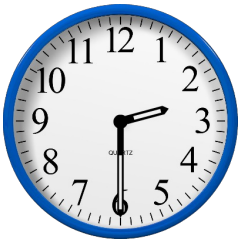
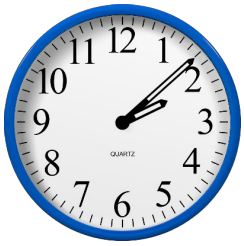
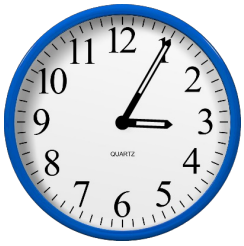
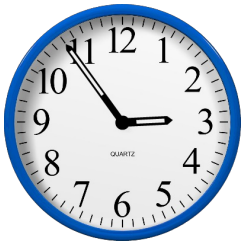

3. Welke klok toont 10:30?

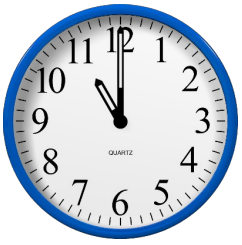
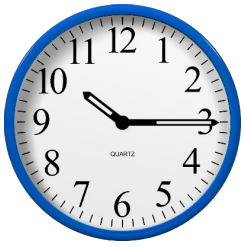
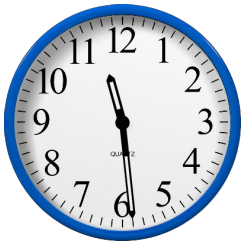
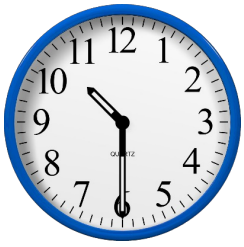

4. Welke klok toont 3:00?

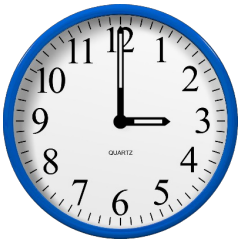
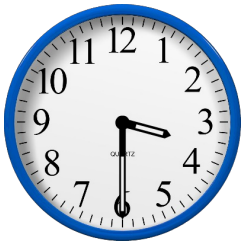
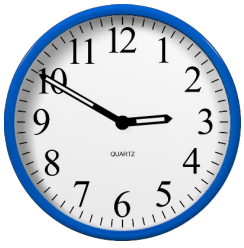
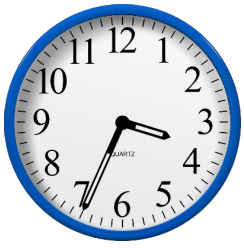

Naam:

JuniorEinstein.nl

Welke klok hoort bij de digitale tijd? (hele en halve uren)

Oefening 2

1. Welke klok toont 8:00?

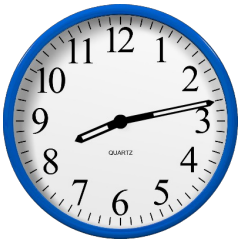
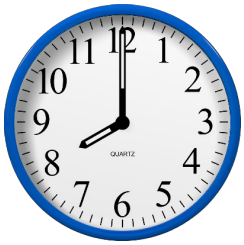
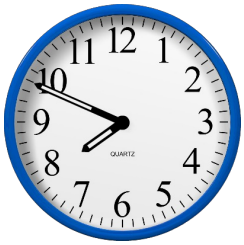
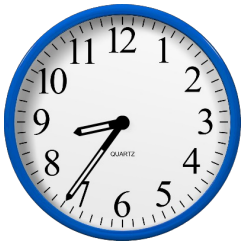

2. Welke klok toont 8:00?

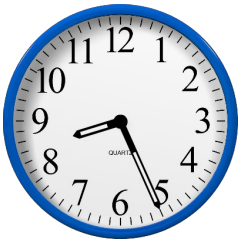
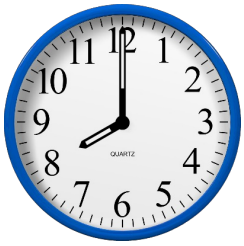
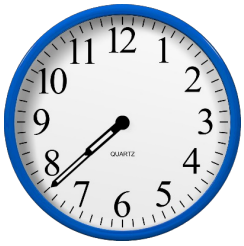
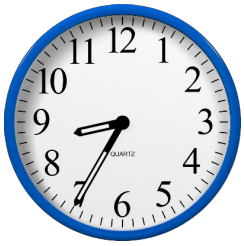

3. Welke klok toont 8:00?

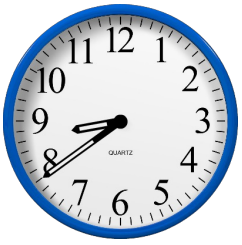
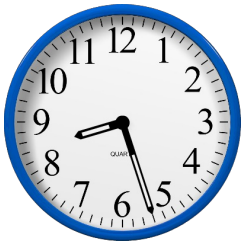
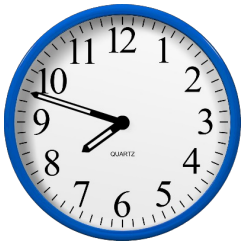
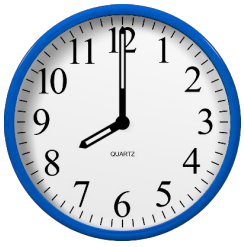

4. Welke klok toont 1:30?

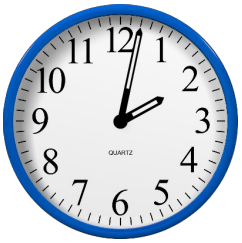
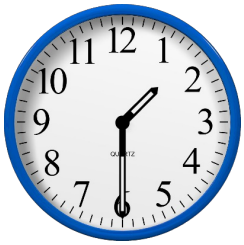
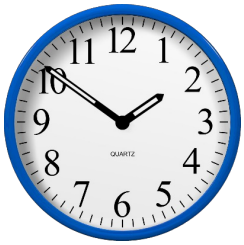
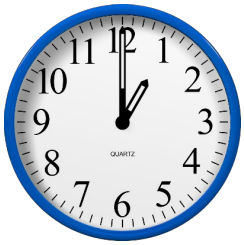

Naam:

JuniorEinstein.nl

Welke klok hoort bij de digitale tijd? (hele en halve uren)

Oefening 3

1. Welke klok toont 4:30?

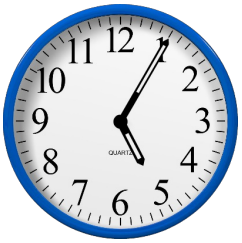
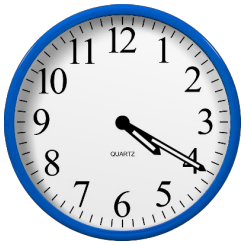
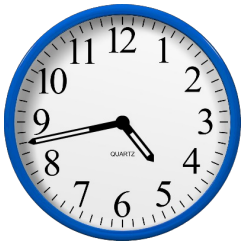
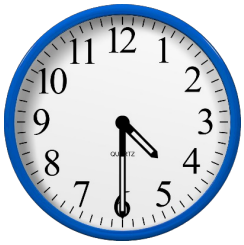

2. Welke klok toont 8:00?

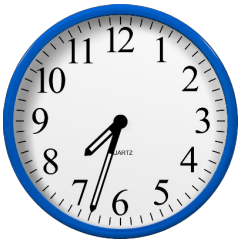
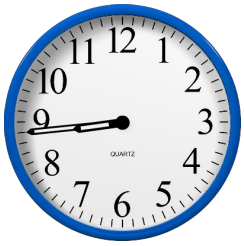
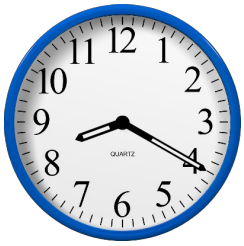
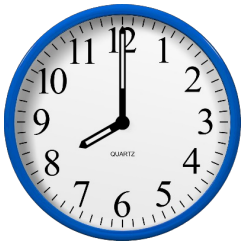

3. Welke klok toont 11:30?

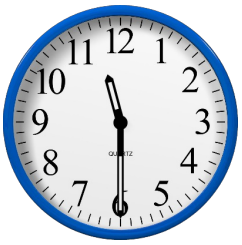
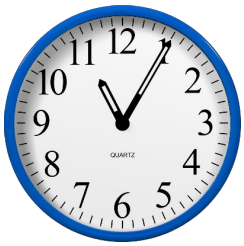
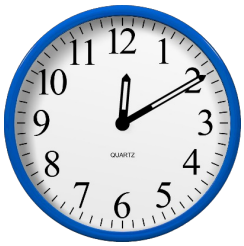
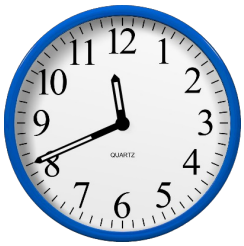

4. Welke klok toont 8:30?

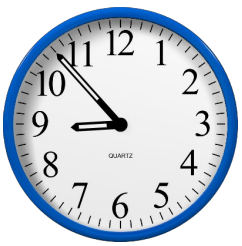
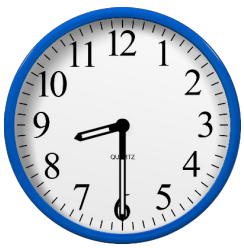
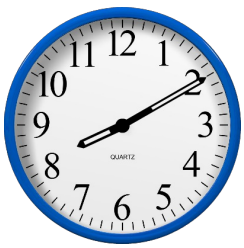
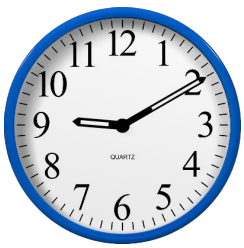

Naam:

JuniorEinstein.nl

Welke klok hoort bij de digitale tijd? (hele en halve uren)

Oefening 4

1. Welke klok toont 8:00?

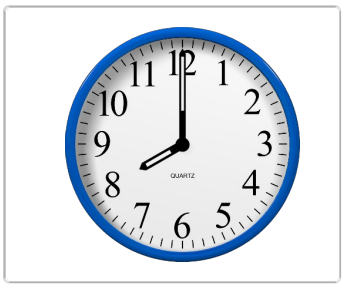
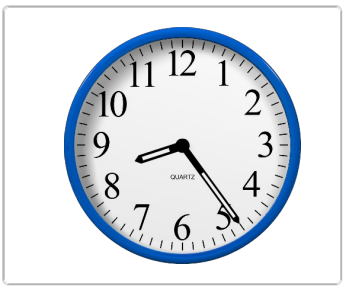
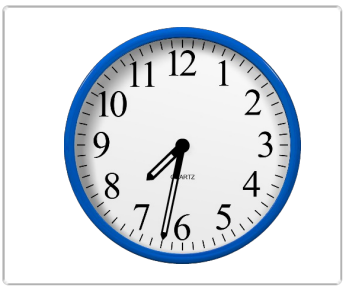
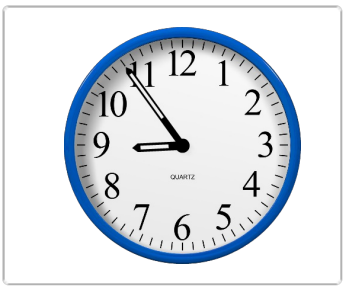

2. Welke klok toont 2:30?

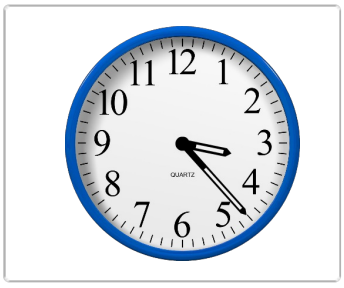
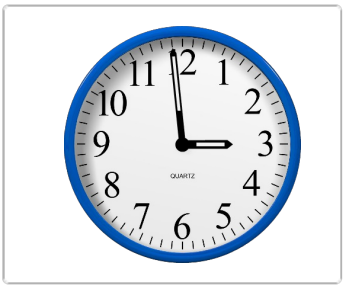
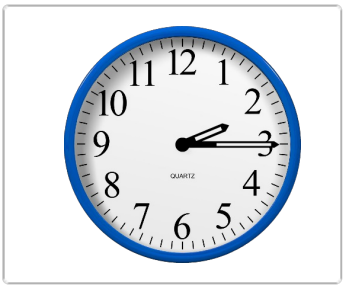
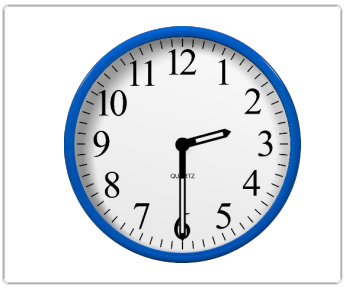

3. Welke klok toont 6:00?

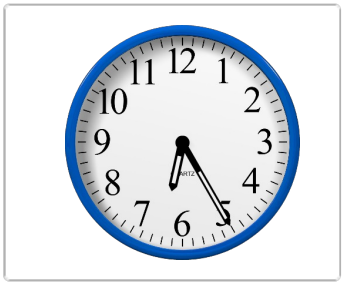
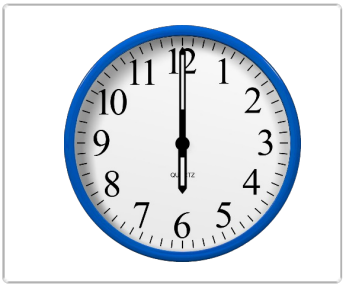
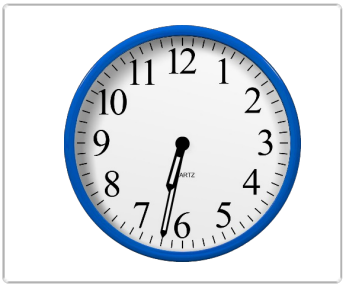
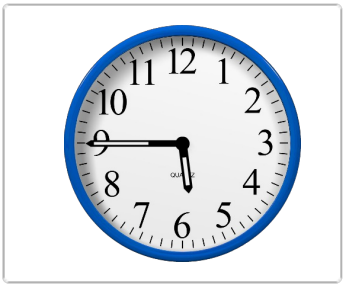

4. Welke klok toont 9:30?

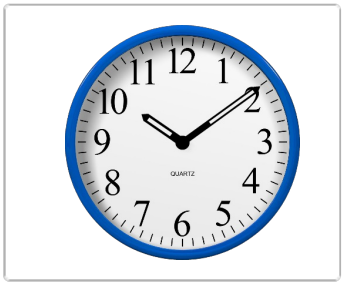
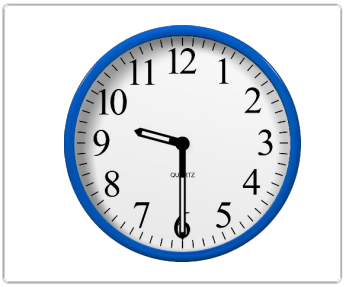
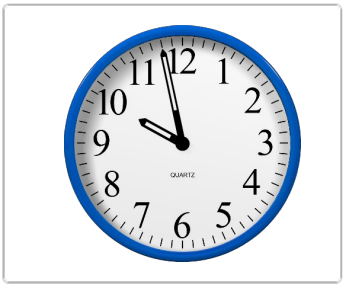
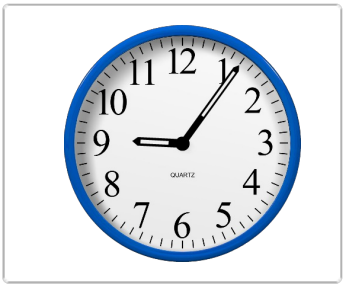

Naam:

JuniorEinstein.nl

Welke klok hoort bij de digitale tijd? (hele en halve uren)

Oefening 1

1.

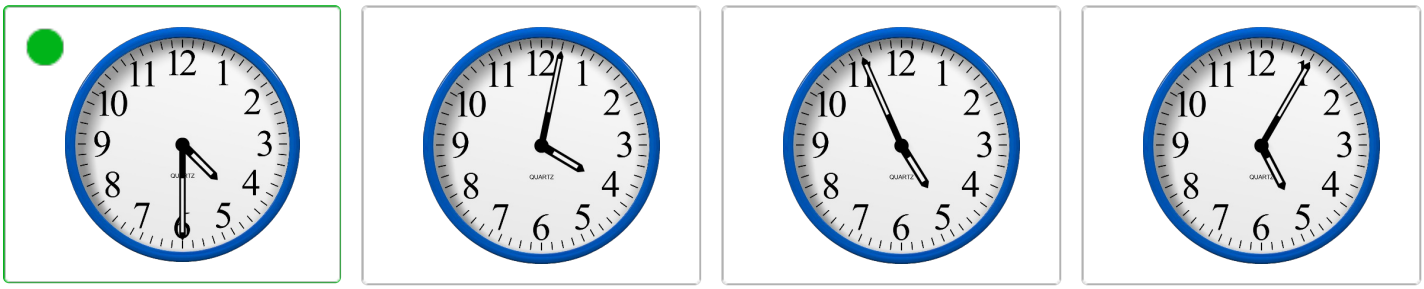

Welke klok toont 4:30?

2.

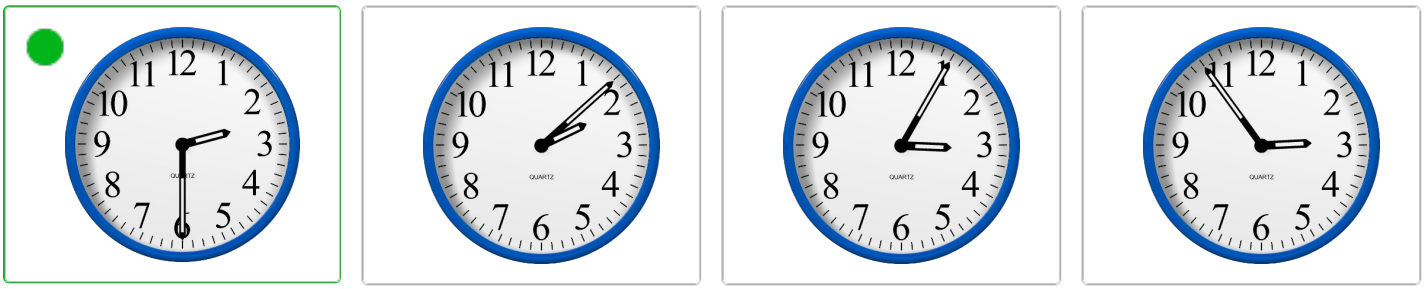

Welke klok toont 2:30?

3.

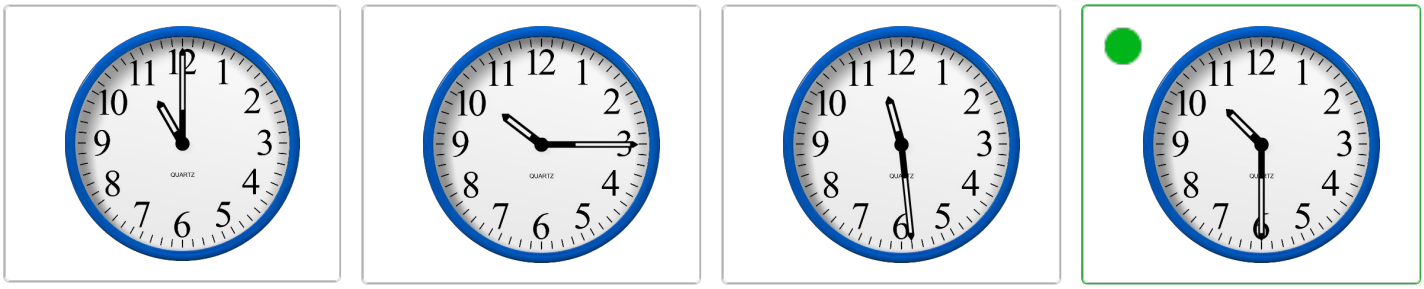

Welke klok toont 10:30?

4.

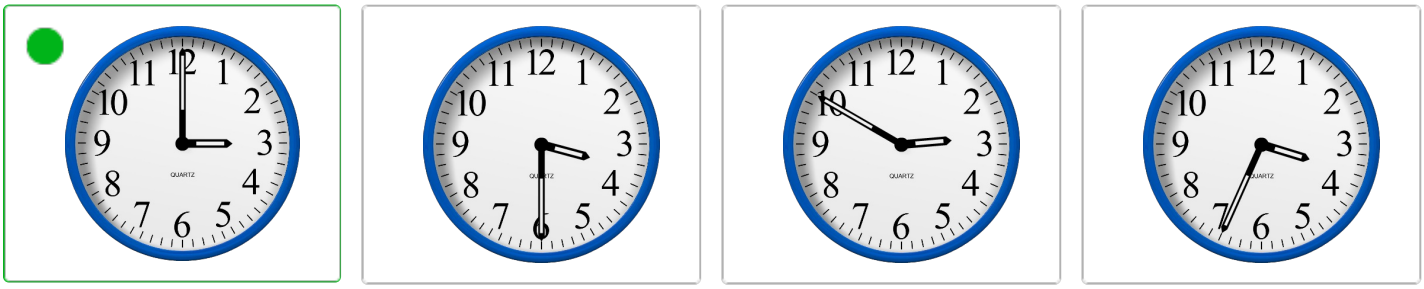

Welke klok toont 3:00?

Naam:

JuniorEinstein.nl

Welke klok hoort bij de digitale tijd? (hele en halve uren)

Oefening 2

1.

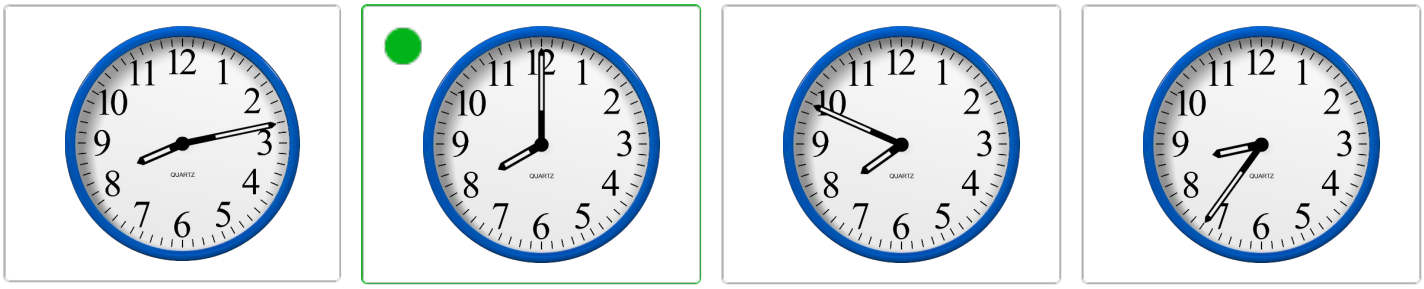

Welke klok toont 8:00?

2.

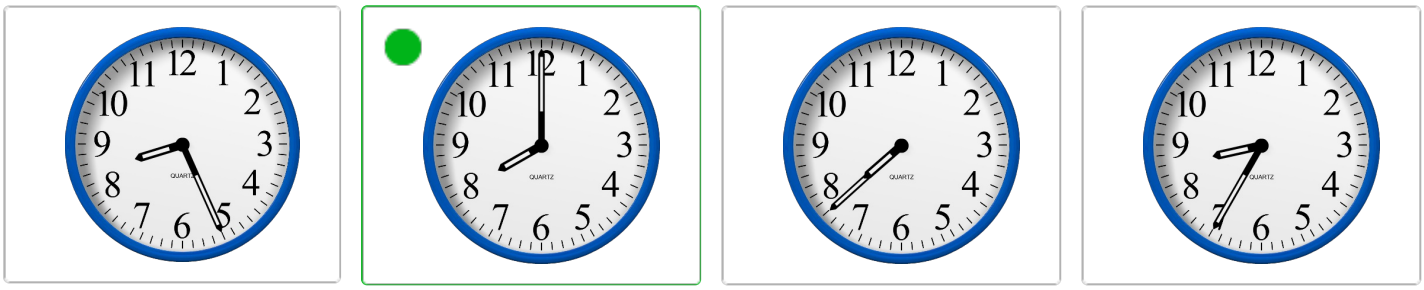

Welke klok toont 8:00?

3.

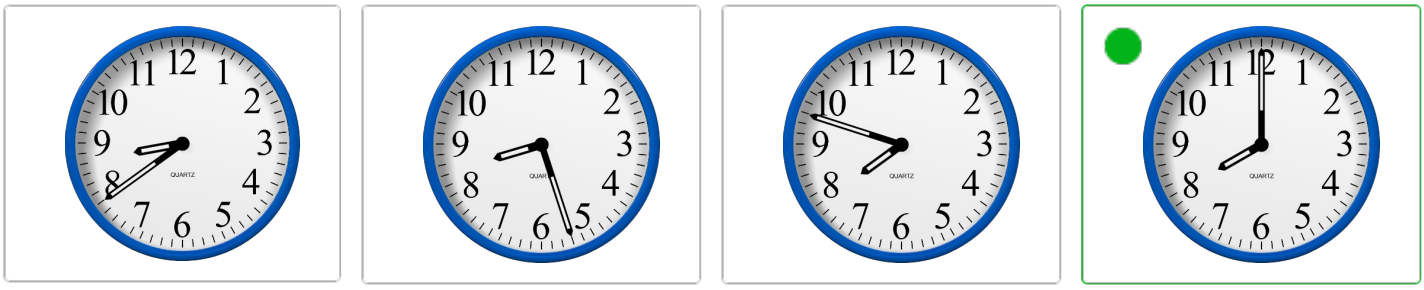

Welke klok toont 8:00?

4.

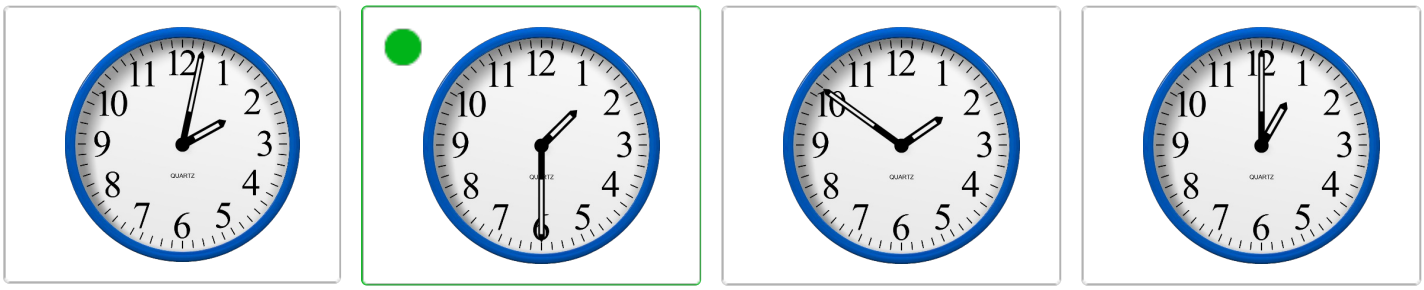

Welke klok toont 1:30?

Naam:

JuniorEinstein.nl

Welke klok hoort bij de digitale tijd? (hele en halve uren)

Oefening 3

1.

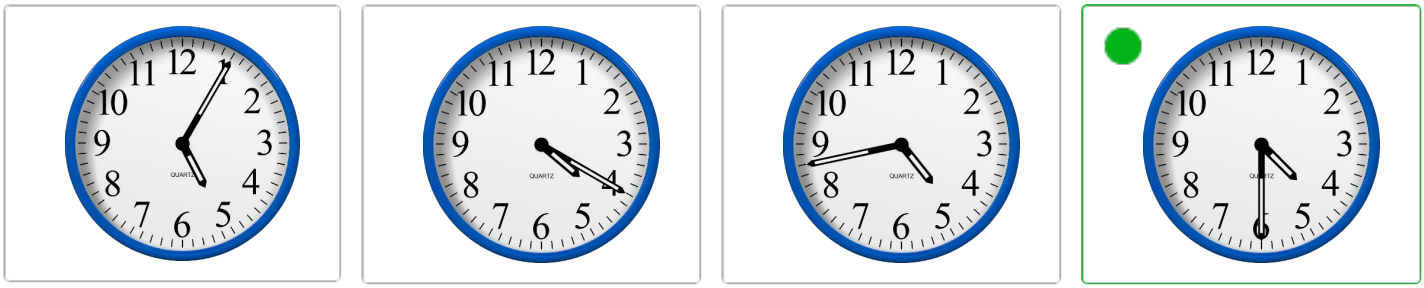

Welke klok toont 4:30?

2.

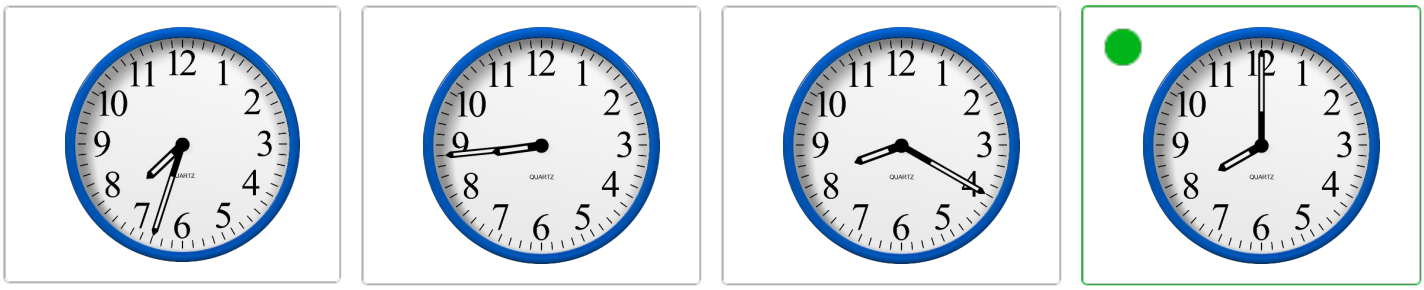

Welke klok toont 8:00?

3.

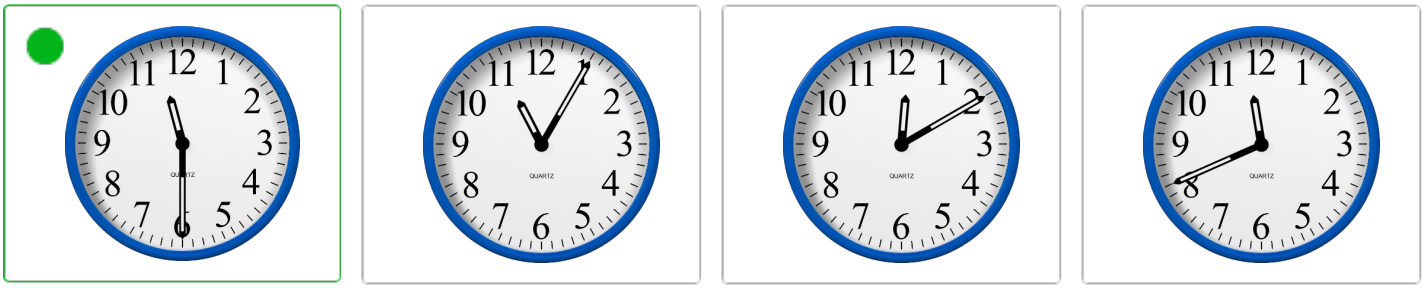

Welke klok toont 11:30?

4.

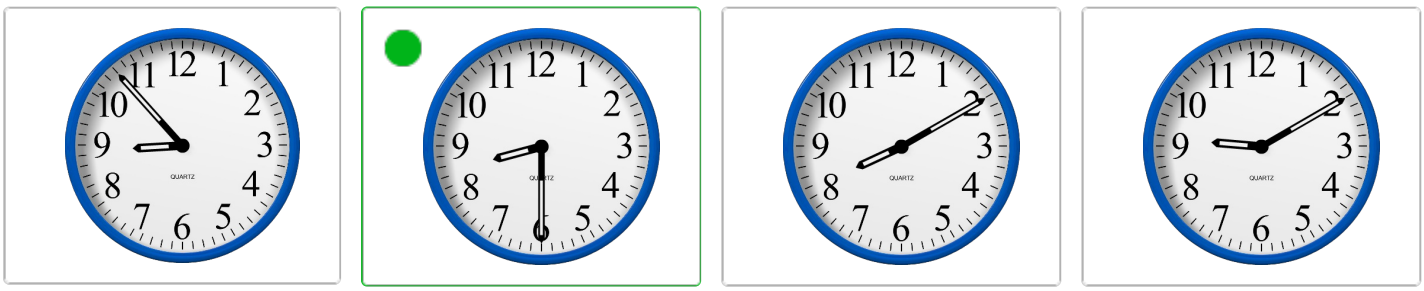

Welke klok toont 8:30?

Naam:

JuniorEinstein.nl

Welke klok hoort bij de digitale tijd? (hele en halve uren)

Oefening 4

1.

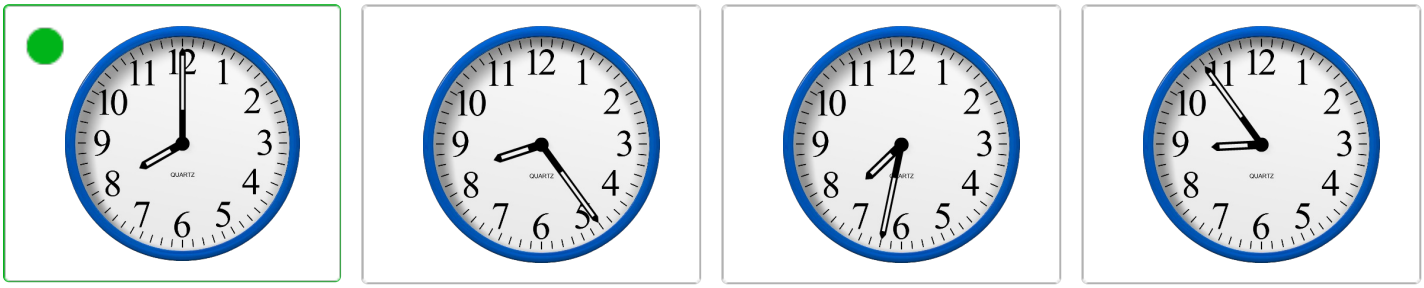

Welke klok toont 8:00?

2.

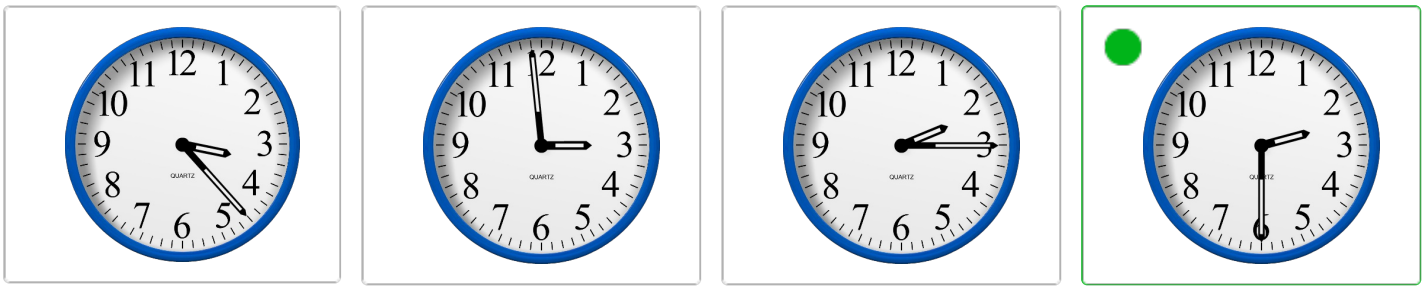

Welke klok toont 2:30?

3.

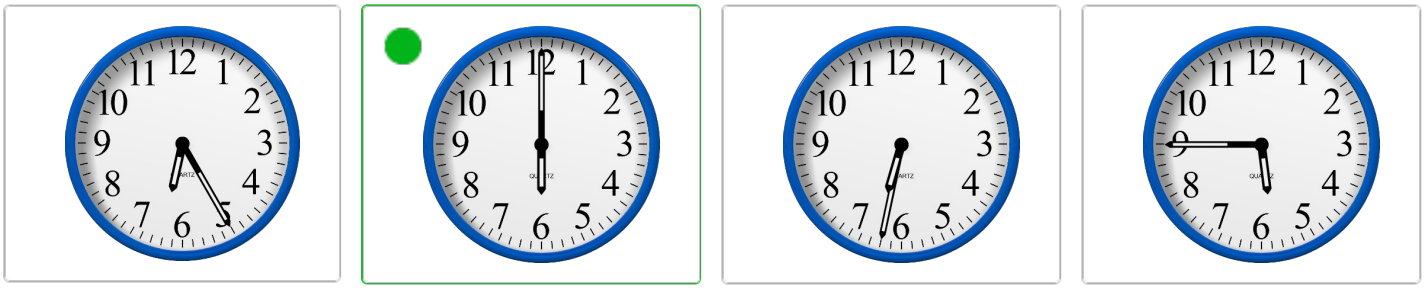

Welke klok toont 6:00?

4.

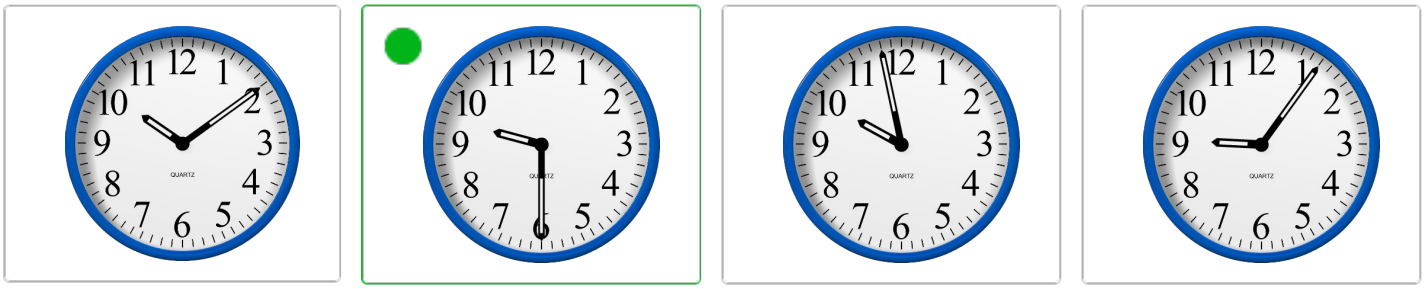

Welke klok toont 9:30?