Dobbelsteen

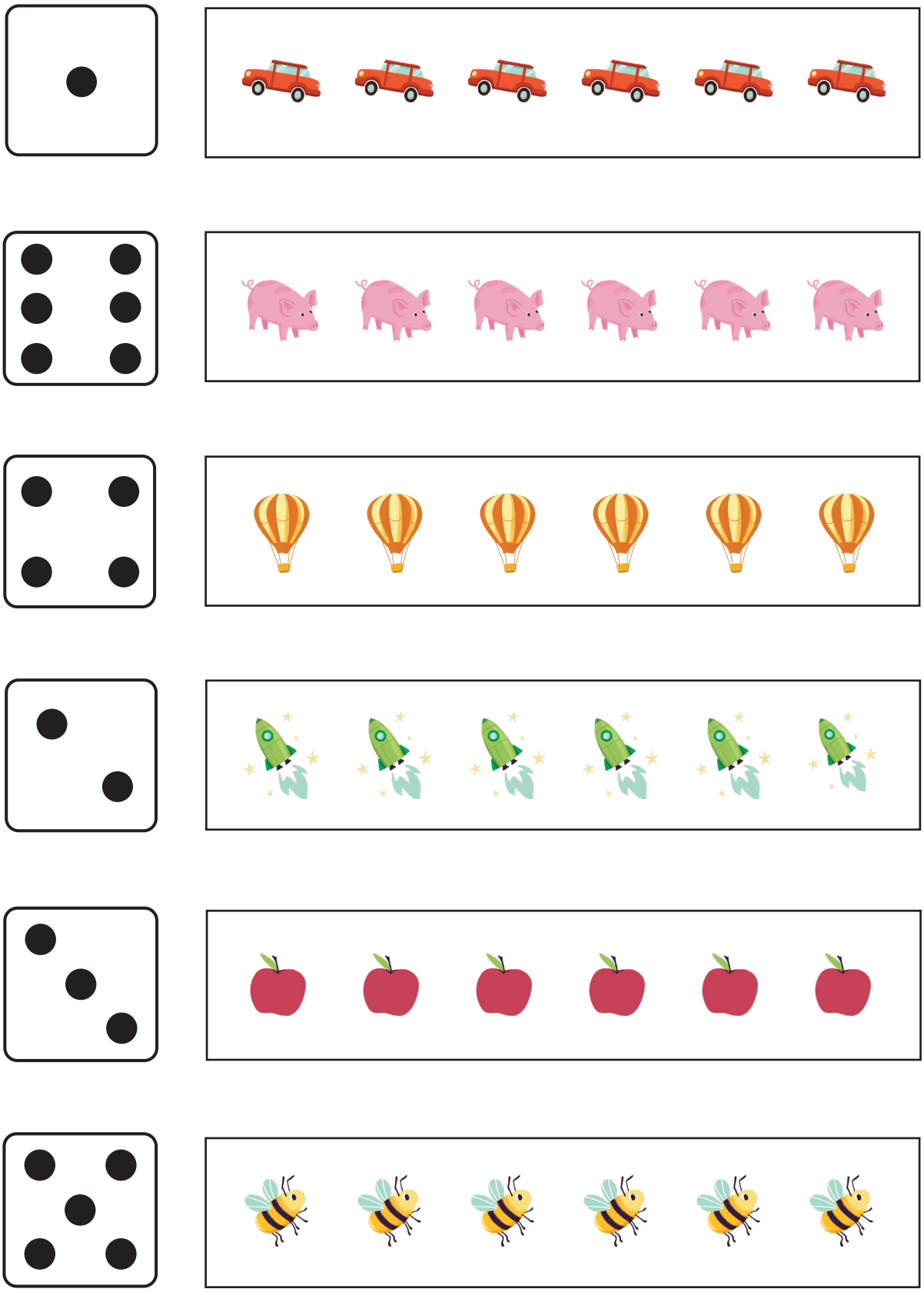

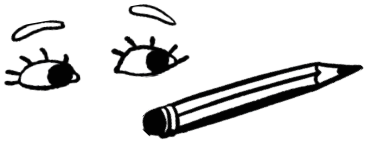

Hoeveel ogen staan er op de dobbelsteen?
Zet een rondje om het juiste aantal plaatjes.