Cijfers

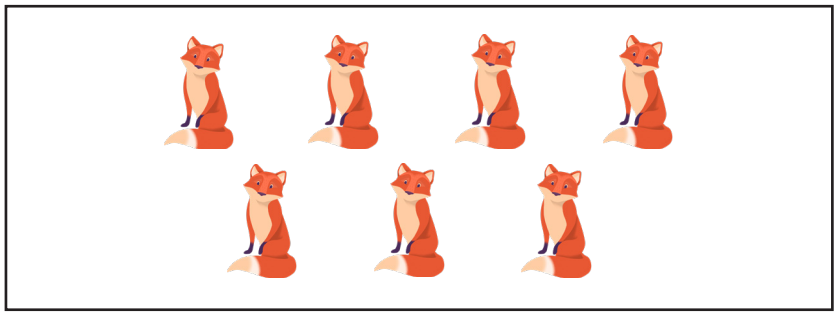

6

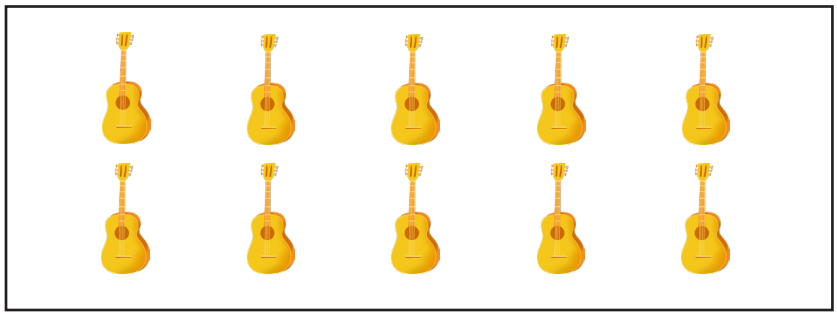

8

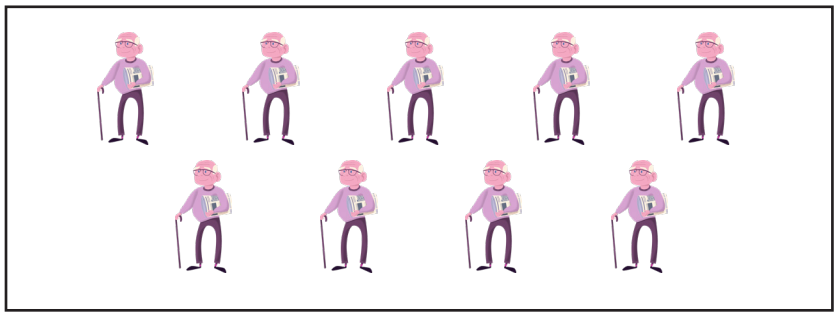

7

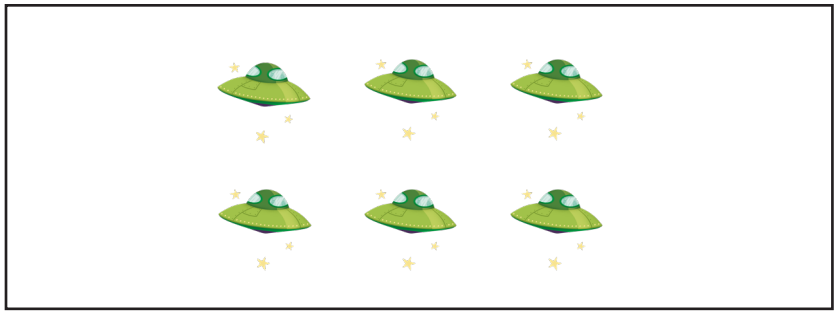

9

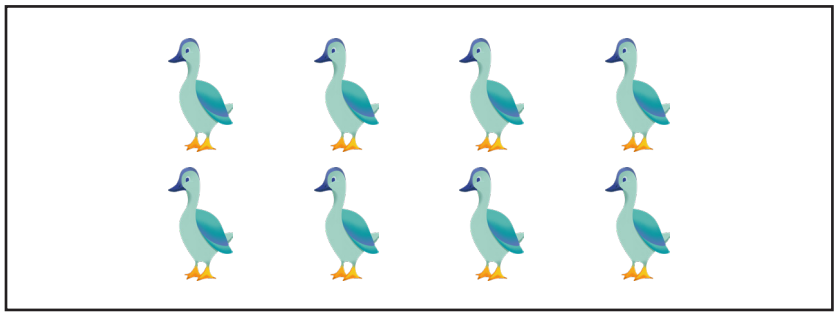

10

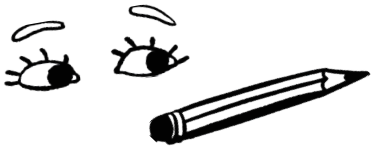

Hoeveel plaatjes zie je?
Trek een lijn naar het juiste cijfer.