Cijfers

3	○ ○ ○ ○ ○
0	○ ○ ○ ○ ○
5	○ ○ ○ ○ ○
4	○ ○ ○ ○ ○
2	○ ○ ○ ○ ○
1	○ ○ ○ ○ ○

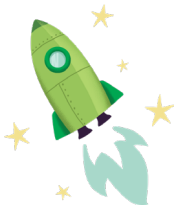

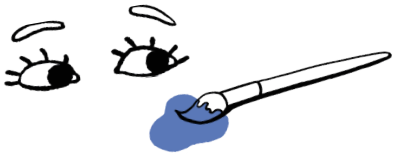

Welk cijfer staat er voor de stippen?
Kleur het juiste aantal stippen.